Name _____ Date _____

Measure and Compare:
Inches and Centimeters

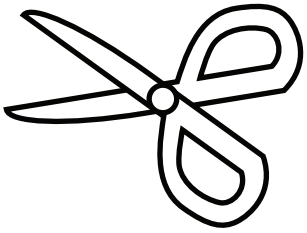

Cut out the ruler at the bottom of the page. Then find the following objects in the room and answer the questions below.

1. The width of the pair of scissors is:

_____ **centimeters**

_____ **inches**

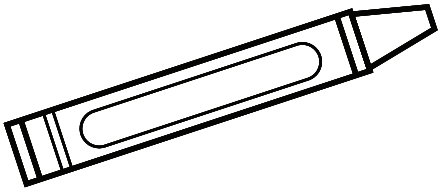

2. The width of the crayon is:

_____ **centimeters**

_____ **inches**

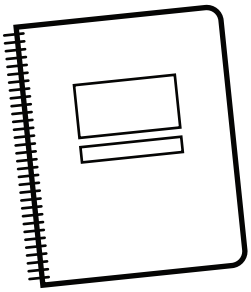

3. The width of the notebook is:

_____ **centimeters**

_____ **inches**

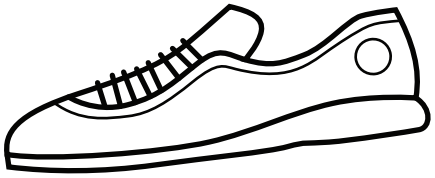

4. The width of the shoe is:

_____ **centimeters**

_____ **inches**

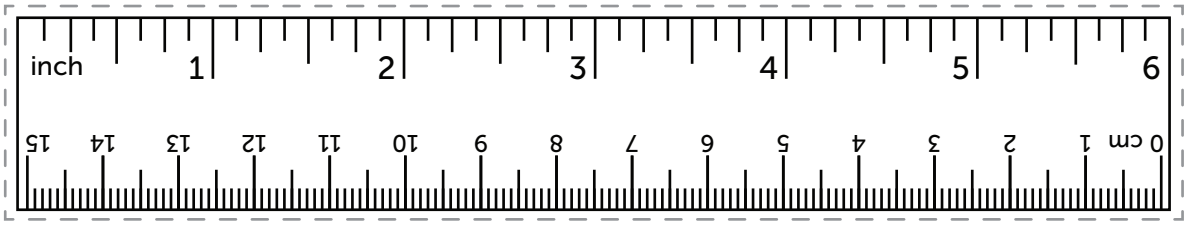

Print at 100% to ensure the ruler is accurate:

© ThuVienTiengAnh.Com