Missing Number Puzzles

These puzzles are tricky!

Use 1 through 4 to finish each equation. Use each number only once.
Each column is a math equation. Each row is a math equation.
HINT: Multiply BEFORE you add and subtract!

1.

	X		8
-		+	
	+		4
-1		5	

2.

	X		2
+		+	
	X		12
4		6	

3.

	X		2
-		X	
	-		-1
-2		8	

4.

	X		6
X		-	
	+		5
3		-2	

Answers

1.

2	X	4	8
-		+	
3	+	1	4
-1		5	

2.

1	X	2	2
+		+	
3	X	4	12
4		6	

3.

1	X	2	2
-		X	
3	-	4	-1
-2		8	

4.

3	X	2	6
X		-	
1	+	4	5
3		-2	

© ThuVienTiengAnh.Com