Missing Number Puzzles

These puzzles are tricky!

Use 1 through 9 to finish each equation. Use each number only once.
Each column is a math equation. Each row is a math equation.
HINT: Multiply and divide BEFORE you add and subtract!

1.

	+		+		18
-		×		-	
	-		×		5
-		-		/	
	+		/	2	8
-11		2		5	

2.

	×		+		35
-		-		+	
	/	2	+		3
-		-		-	
	×		+		47
-7		0		4	

3.

	-		-		3
+		-		×	
	+		-		1
×		×		-	
4	-		-		-13
27		-15		-2	

4.

	+	7	+		17
+		×		/	
	×		+		11
×		+		×	
	-		×		-13
44		9		18	

Answers

1.

3	+	8	+	7	18
-		×		-	
9	-	1	×	4	5
-		-		/	
5	+	6	/	2	8
-11		2		5	

2.

3	×	9	+	8	35
-		-		+	
4	/	2	+	1	3
-		-		-	
6	×	7	+	5	47
-7		0		4	

3.

7	-	3	-	1	3
+		-		×	
5	+	2	-	6	1
×		×		-	
4	-	9	-	8	-13
27		-15		-2	

4.

4	+	7	+	6	17
+		×		/	
8	×	1	+	3	11
×		+		×	
5	-	2	×	9	-13
44		9		18	

© ThuVienTiengAnh.Com