Missing Number Puzzles

These puzzles are tricky!

Use 1 through 9 to finish each equation. Use each number only once.
Each column is a math equation. Each row is a math equation.
HINT: Multiply and divide BEFORE you add and subtract!

1.

	-		-		-13
+		-		/	
	×	4	+		31
+		-		+	
	-		+		4
17		0		3	

2.

8	/		-		3
+		-		+	
	-		+		2
+		-		+	
	-		×		-31
16		-9		16	

3.

	+		-		3
×		+		-	
5	-		+		8
+		+		-	
	/		+		3
51		9		0	

4.

	/		×		10
-		-		+	
	-		/	3	6
×		-		-	
	-		+		3
-4		-11		-1	

Answers

1.

2	-	9	-	6	-13
+		-		/	
7	×	4	+	3	31
+		-		+	
8	-	5	+	1	4
17		0		3	

2.

8	/	2	-	1	3
+		-		+	
3	-	7	+	6	2
+		-		+	
5	-	4	×	9	-31
16		-9		16	

3.

9	+	2	-	8	3
×		+		-	
5	-	4	+	7	8
+		+		-	
6	/	3	+	1	3
51		9		0	

4.

4	/	2	×	5	10
-		-		+	
8	-	6	/	3	6
×		-		-	
1	-	7	+	9	3
-4		-11		-1	

© ThuVienTiengAnh.Com