Missing Number Puzzles

These puzzles are tricky!

Use 1 through 9 to finish each equation. Use each number only once.
Each column is a math equation. Each row is a math equation.
HINT: Multiply and divide BEFORE you add and subtract!

1.

	+		X		44
+		+		+	
	+		X	3	27
/		-		-	
	+		+		8
11		11		6	

2.

	X		-		22
+		+		X	
	X		-		-6
+		+		/	
	+		+	4	17
12		16		10	

3.

	-		/	4	3
+		-		X	
	X		-		5
X		+		-	
	-		-		-4
11		7		35	

4.

	-		+		9
/		+		+	
	X		+		14
X		X		X	
	-	5	-		-13
3		19		79	

Answers

1.

8	+	9	X	4	44
+		+		+	
6	+	7	X	3	27
/		-		-	
2	+	5	+	1	8
11		11		6	

2.

3	X	9	-	5	22
+		+		X	
2	X	1	-	8	-6
+		+		/	
7	+	6	+	4	17
12		16		10	

3.

5	-	8	/	4	3
+		-		X	
2	X	7	-	9	5
X		+		-	
3	-	6	-	1	-4
11		7		35	

4.

6	-	4	+	7	9
/		+		+	
2	X	3	+	8	14
X		X		X	
1	-	5	-	9	-13
3		19		79	

© ThuVienTiengAnh.Com