Missing Number Puzzles

These puzzles are tricky!

Use 1 through 9 to finish each equation. Use each number only once.
Each column is a math equation. Each row is a math equation.
HINT: Multiply and divide BEFORE you add and subtract!

1.

	-		X	8	-25
+		+		-	
	+		+		13
-		-		+	
	X		/		15
11		-1		7	

2.

	-		X		-4
-		-		X	
	/		-		0
-		X		+	
	+		-	6	8
-10		-17		34	

3.

	-		+		10
X		-		-	
	X		+		55
+		+		X	
1	X		-		1
25		1		-19	

4.

	/		X	5	15
X		+		+	
	+		-		-1
-		-		+	
	X		-		41
12		-4		16	

Answers

1.

7	-	4	X	8	-25
+		+		-	
9	+	1	+	3	13
-		-		+	
5	X	6	/	2	15
11		-1		7	

2.

3	-	1	X	7	-4
-		-		X	
8	/	2	-	4	0
-		X		+	
5	+	9	-	6	8
-10		-17		34	

3.

3	-	2	+	9	10
X		-		-	
8	X	6	+	7	55
+		+		X	
1	X	5	-	4	1
25		1		-19	

4.

9	/	3	X	5	15
X		+		+	
2	+	1	-	4	-1
-		-		+	
6	X	8	-	7	41
12		-4		16	

© ThuVienTiengAnh.Com