Missing Number Puzzles

These puzzles are tricky!

Use 1 through 9 to finish each equation. Use each number only once.
Each column is a math equation. Each row is a math equation.
HINT: Multiply and divide BEFORE you add and subtract!

1.

9	+		+		17
+		×		+	
	×		-		14
×		-		/	
	-		-		3
41		32		4	

2.

	-		+		3
-		×		+	
	×		+		31
/		-		×	
	×		+	7	13
1		42		15	

3.

	+		×		53
/		/		+	
	×	3	+		12
+		+		×	
	-		×		3
11		4		29	

4.

	+		+	9	16
-		+		×	
	×		+		43
×		×		/	
	×		+		10
-15		11		18	

Answers

1.

9	+	7	+	1	17
+		×		+	
4	×	5	-	6	14
×		-		/	
8	-	3	-	2	3
41		32		4	

2.

4	-	9	+	8	3
-		×		+	
6	×	5	+	1	31
/		-		×	
2	×	3	+	7	13
1		42		15	

3.

8	+	9	×	5	53
/		/		+	
2	×	3	+	6	12
+		+		×	
7	-	1	×	4	3
11		4		29	

4.

6	+	1	+	9	16
-		+		×	
7	×	5	+	8	43
×		×		/	
3	×	2	+	4	10
-15		11		18	

© ThuVienTiengAnh.Com