The Tallest: Learning Place Value

Rank each item in order from the tallest to the smallest one.
Look at the heights and write the correct orders in the space below.

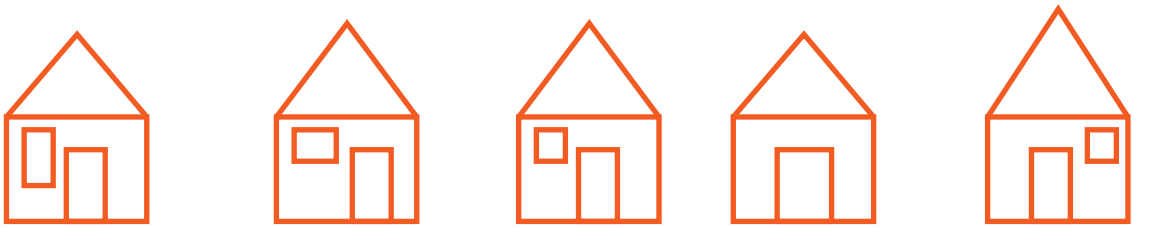

House

497	947	749	479	974

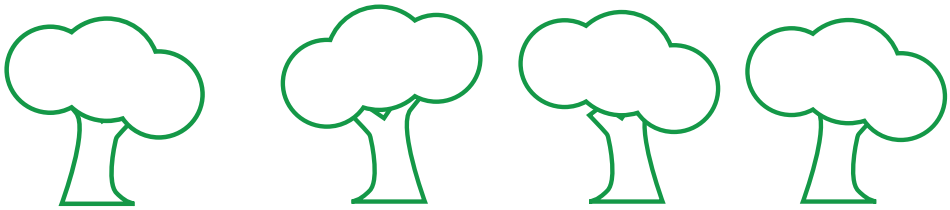

Tree

369	963	693	396	639

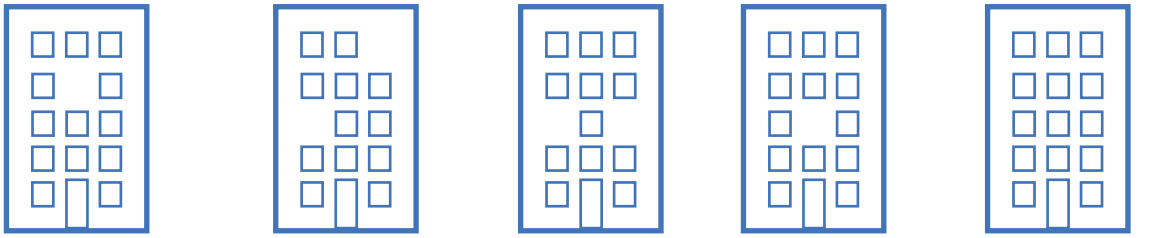

Building

1124	1412	1214	1142	1241

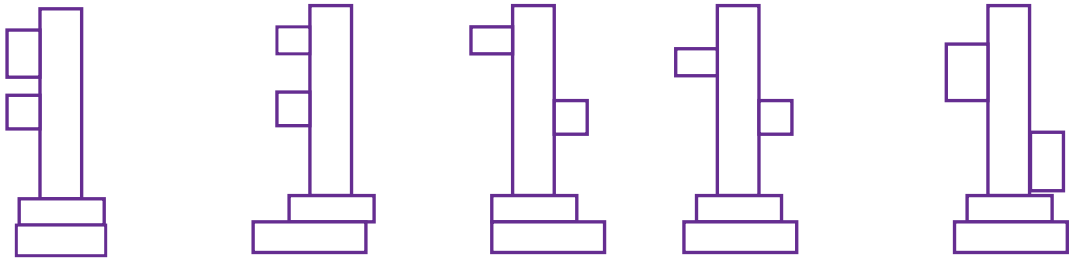

Monument

3658	3586	3685	5368	5638

© ThuVienTiengAnh.Com