


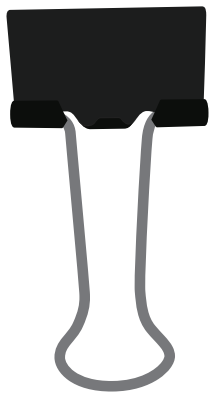
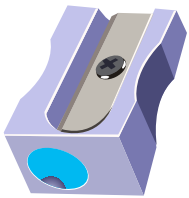


How Tall Are They?

Cut out the ruler, measure each desk item, then write how many inches tall it is.



Four sets of handwriting lines (top solid, middle dashed, bottom solid) for recording measurements. The first set has a dashed vertical line starting from the middle dashed line and ending at the top solid line, with an arrowhead pointing upwards.