Name: _____ Date: _____

Know Your Angles

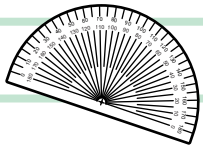

An acute angle is between 0 and 90 degrees.

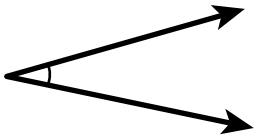

Acute

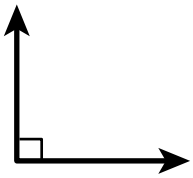

A right angle is 90 degrees.

Right

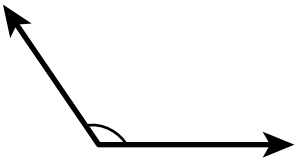

An obtuse angle is between 90 and 180 degrees.

Obtuse

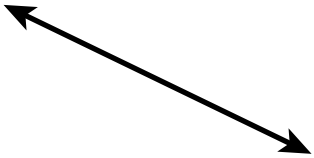

A straight angle is 180 degrees.

Straight

There are four types of angles: acute, right, obtuse, and straight. Identify and classify the following angles.

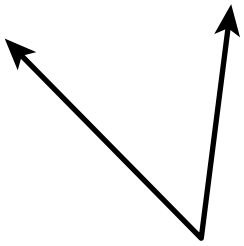

Angle: _____

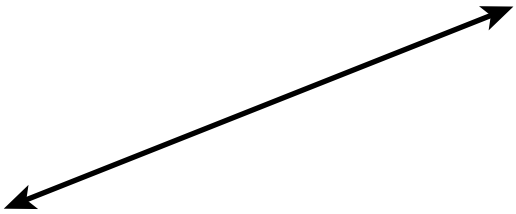

Angle: _____

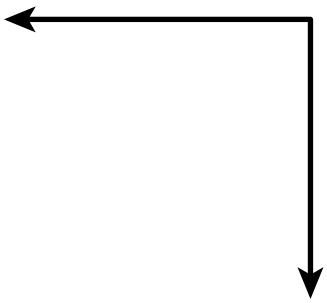

Angle: _____

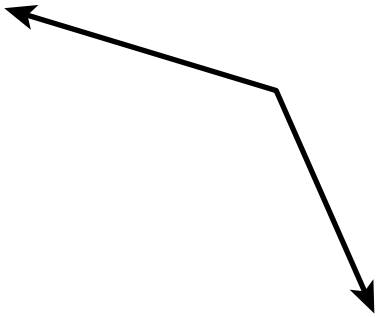

Angle: _____

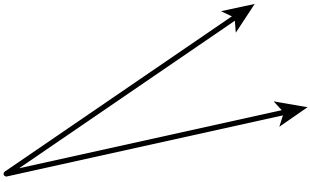

Angle: _____

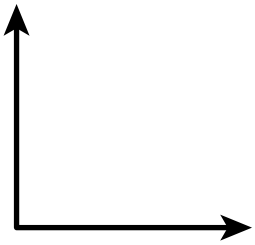

Angle: _____

© ThuVienTiengAnh.Com