COUNT THE INSECTS

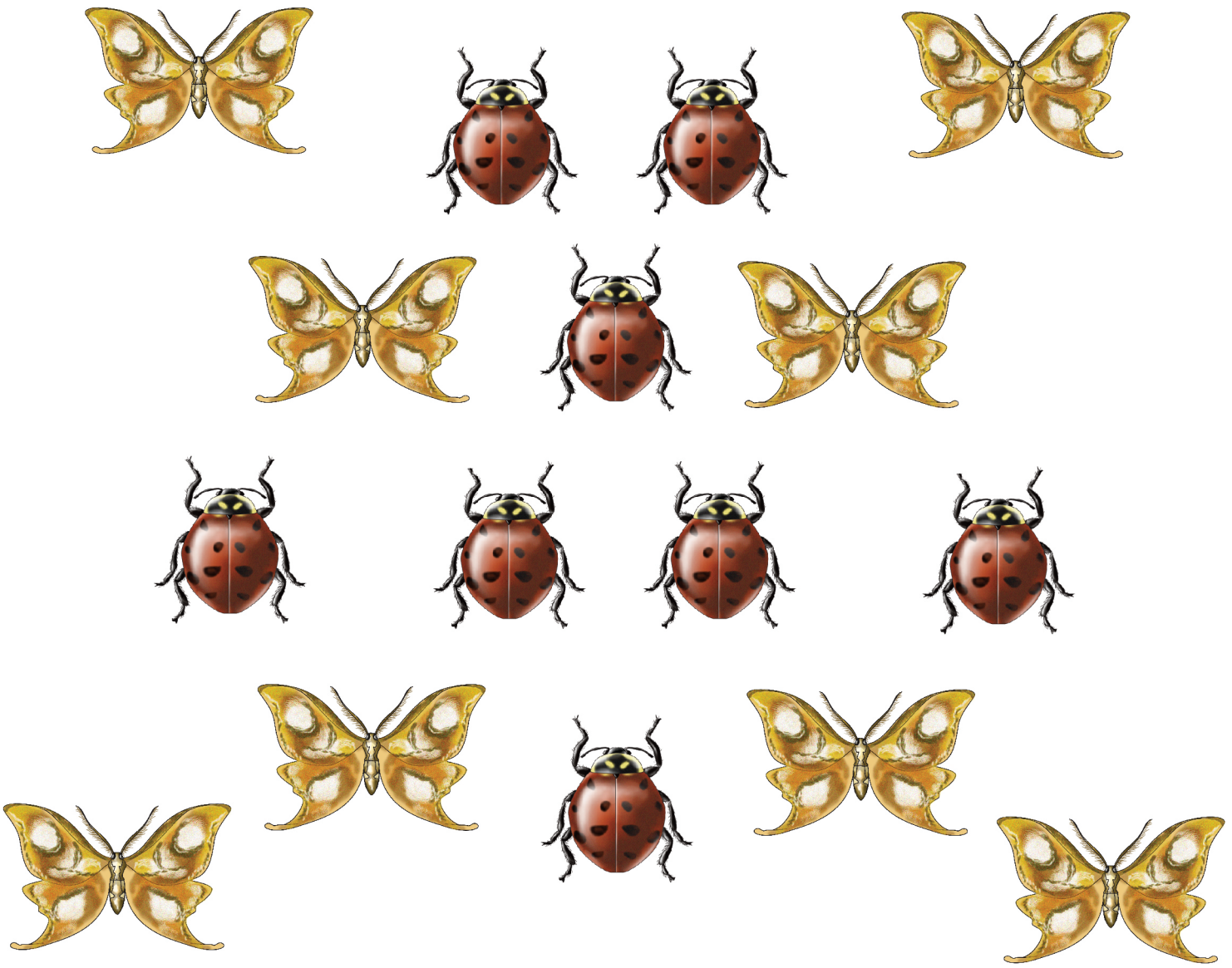

There are 16 insects.

How many Moths?

How many Ladybugs?

Write each number in the box

Moths

Ladybugs

© ThuVienTiengAnh.Com