Monster Money

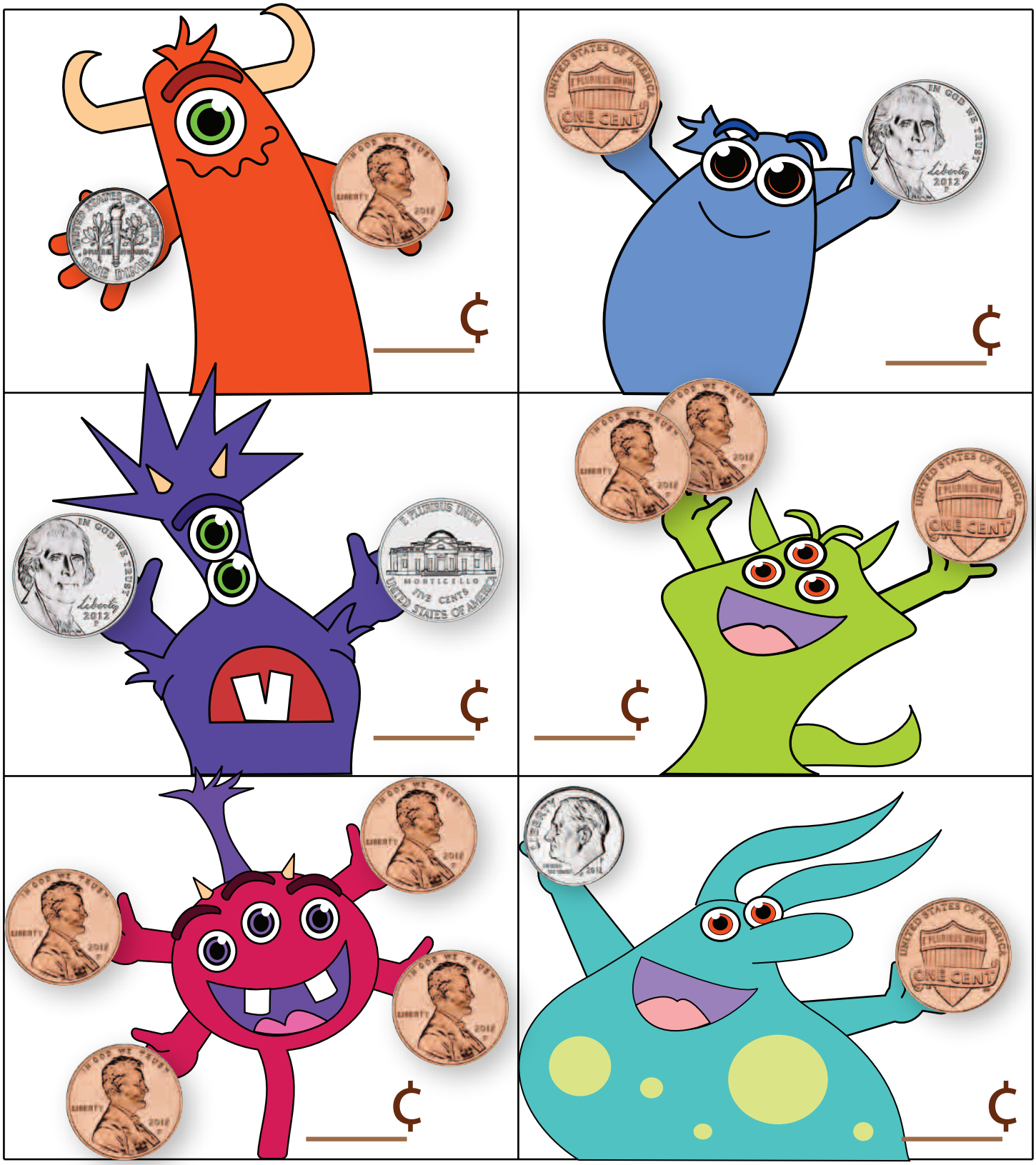

All the monsters have finished their chores. Can you figure out who earned the most money? Write each monster's total amount in the blank space.

© ThuVienTiengAnh.Com