Name: _____ Date: _____

How Many Shapes?

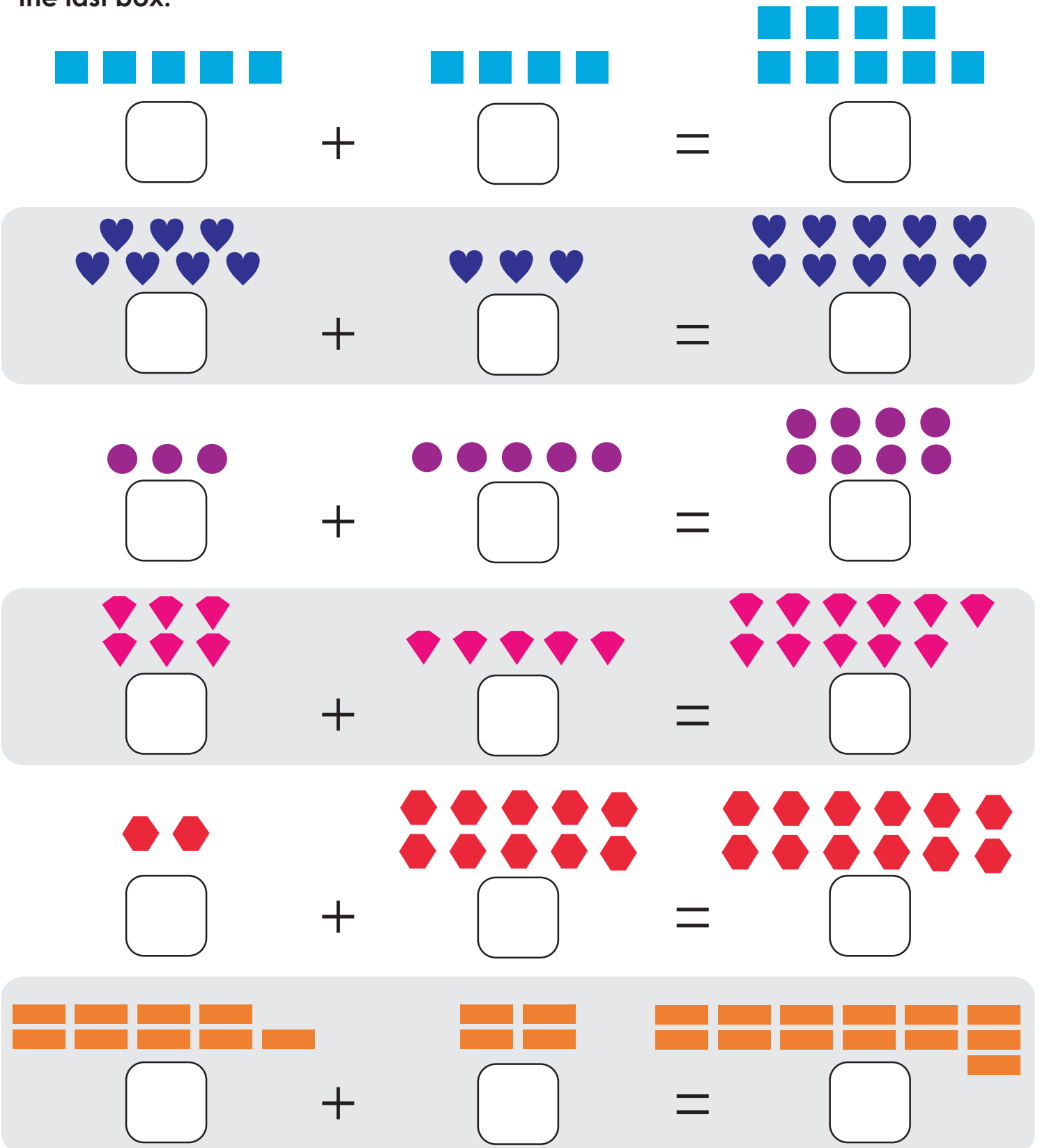

Count the shapes in each group. Write the number in each box and the sum in the last box.

© 2007 - 2020 Education.com