How Many Noses?

Use the drawings to find out how many noses there are in each group of animals.

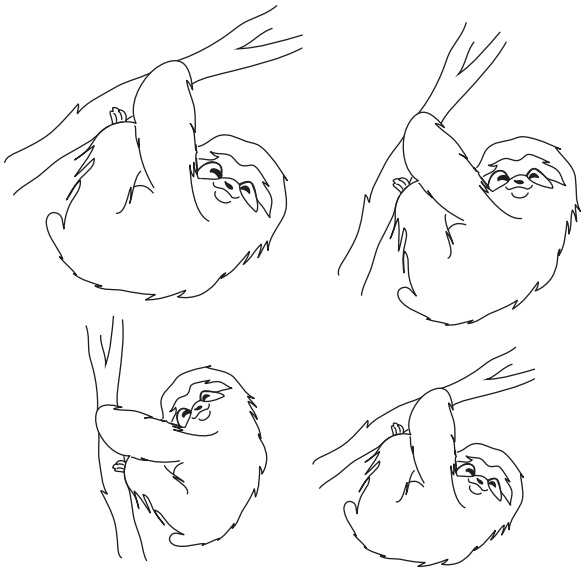

There are_____ noses.

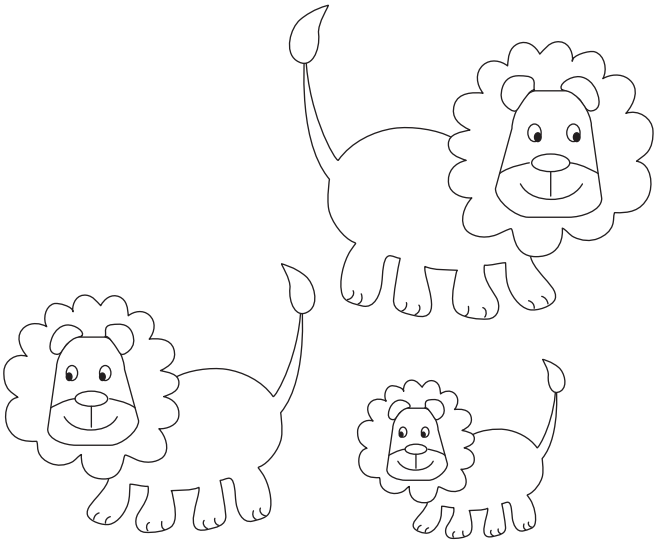

There are_____ noses.

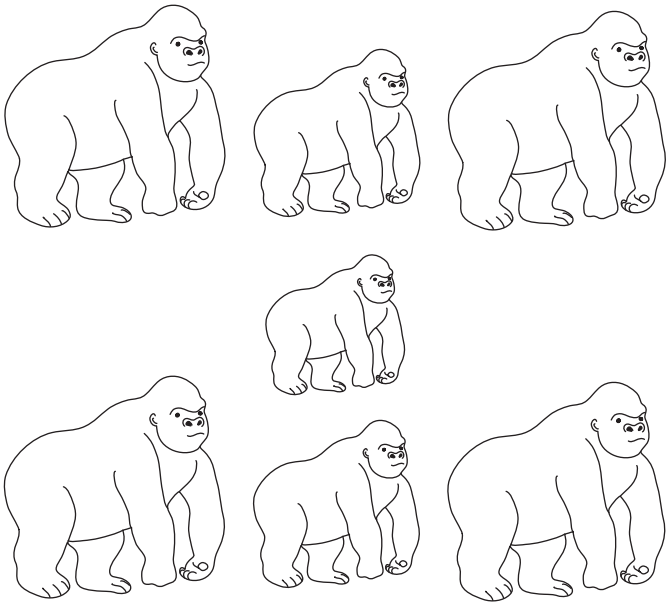

There are_____ noses.

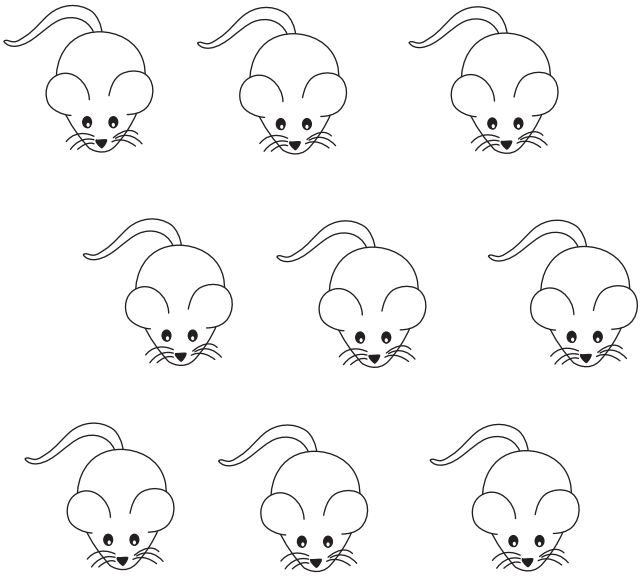

There are_____ noses.

© ThuVienTiengAnh.Com