# How Many Are There?

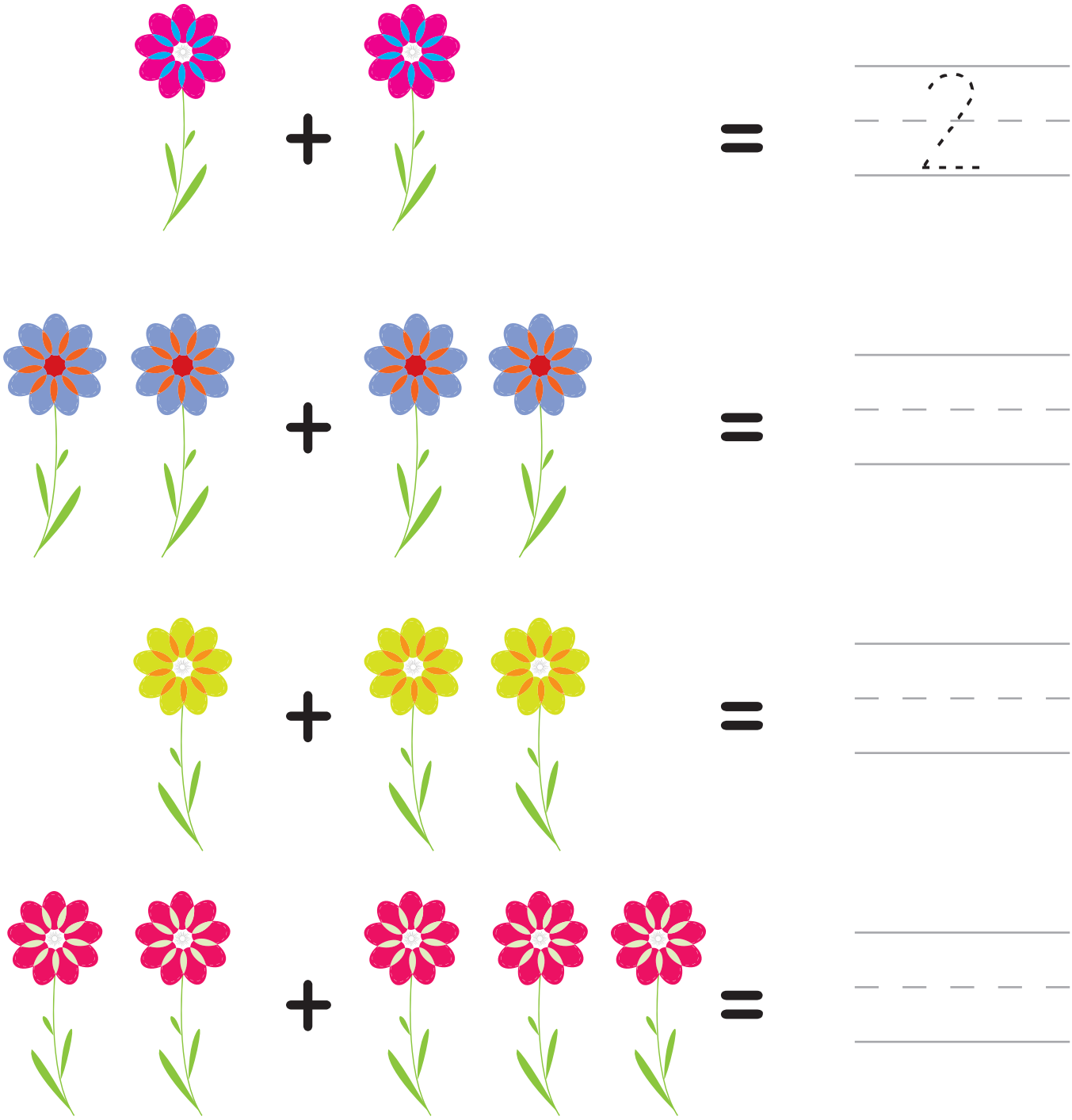

Add together the pretty flowers
and write down how many there are!

© ThuVienTiengAnh.Com