How Many Feet?

Use the drawings to find out how many feet there are in each group of animals.

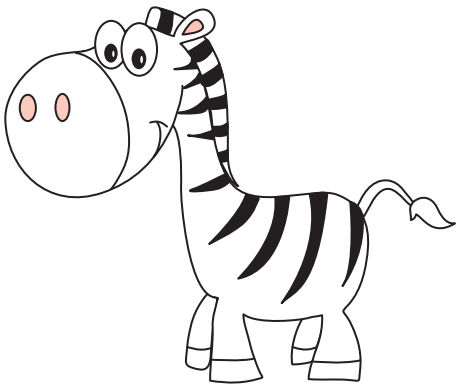

There are_____ feet.

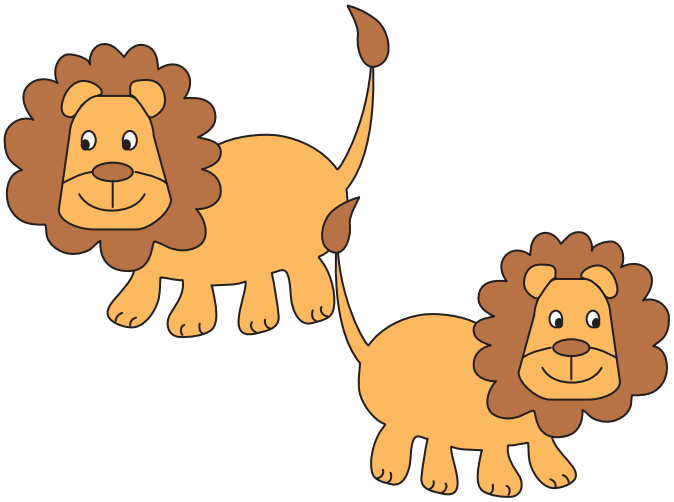

There are_____ feet.

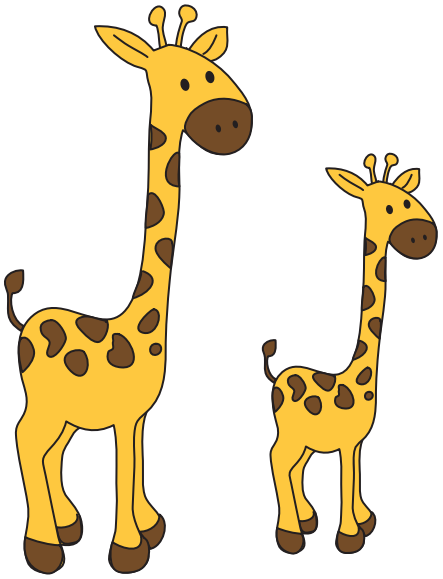

There are_____ feet.

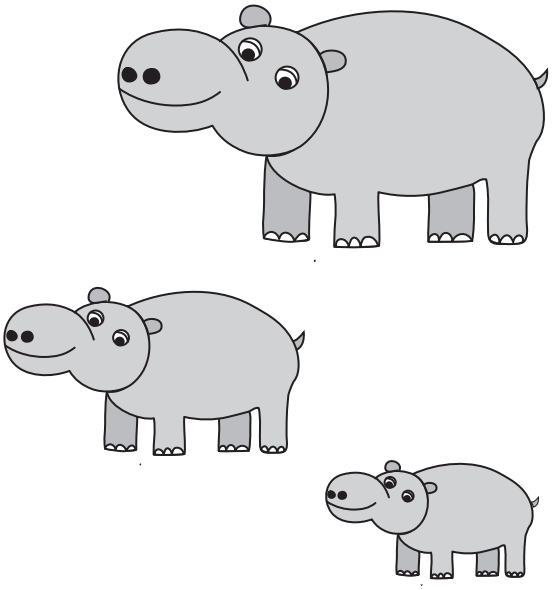

There are_____ feet.

© ThuVienTiengAnh.Com