How Many Ears?

Use the drawings to find out how many ears there are in each group of animals.

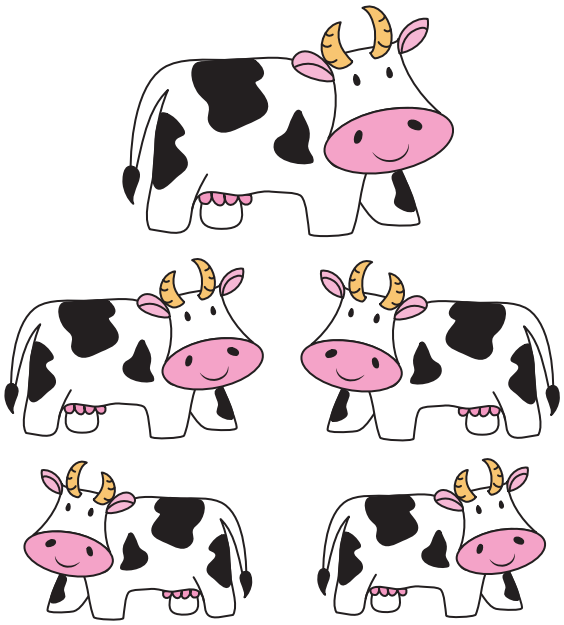

There are_____ ears.

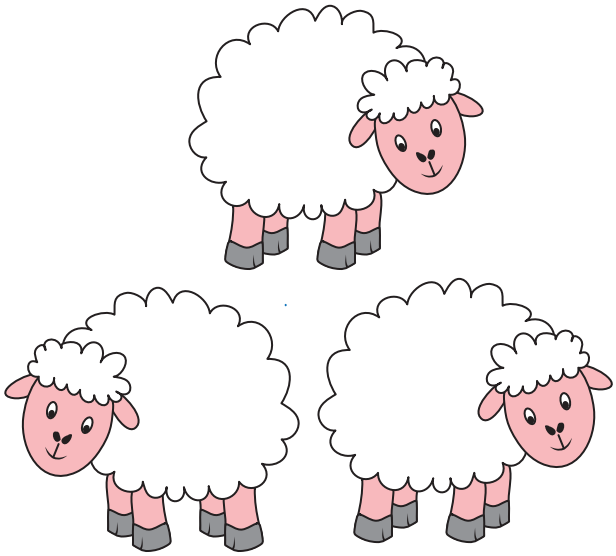

There are_____ ears.

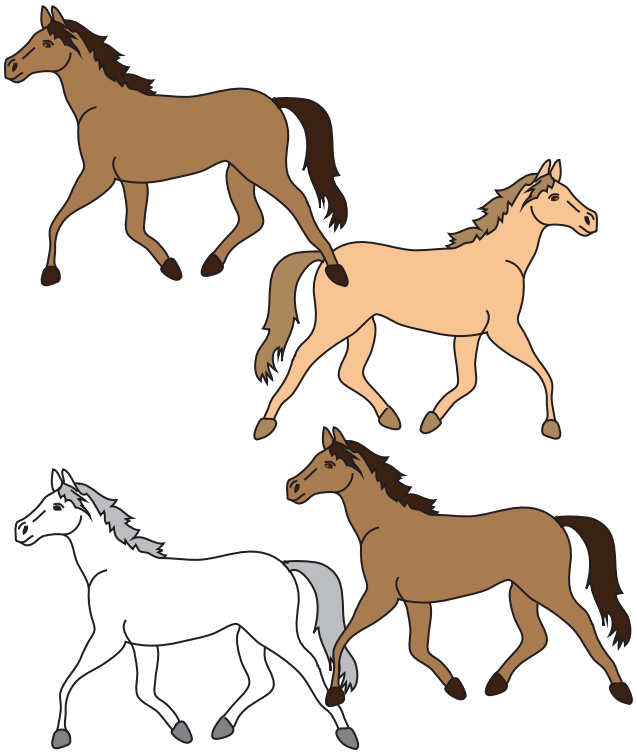

There are_____ ears.

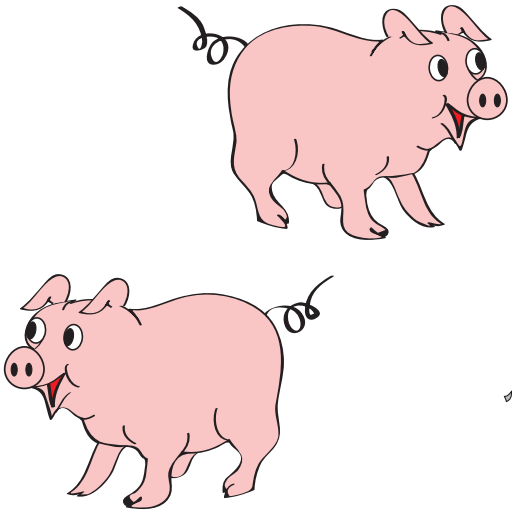

There are_____ ears.

© ThuVienTiengAnh.Com