Birthdays: Last Year, This Year, Next Year

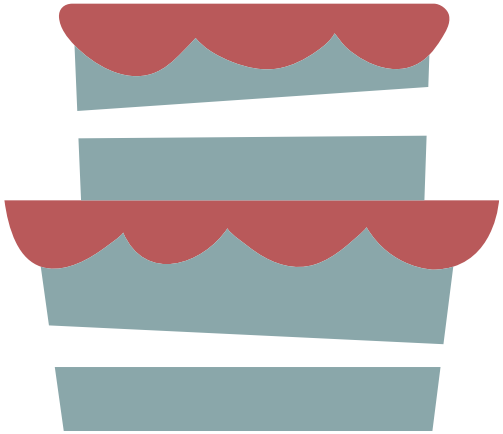

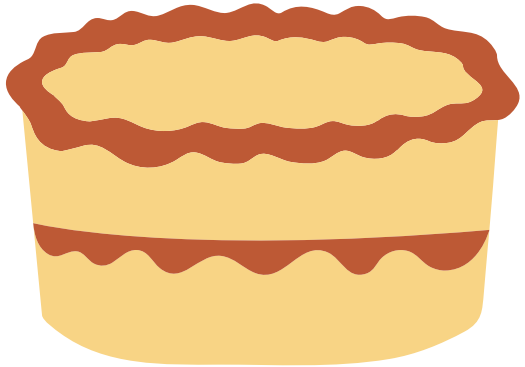

How many candles were on your birthday cake last year?

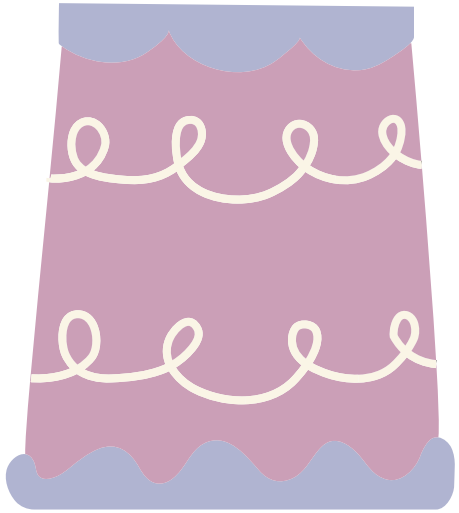

How many candles are on your birthday cake this year?

How many candles will be on your birthday cake next year?

Draw the number of candles you had on each cake!

© ThuVienTiengAnh.Com