Name _____ Date _____

How Do You Know They're Equivalent?

Directions: Determine how you know that the pictures show equivalent fractions. Complete the sentence stems with your reasoning.

1.

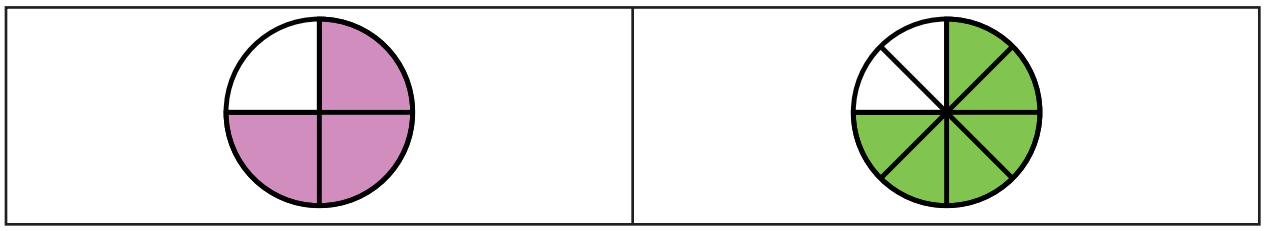

Explanation: The fractions are equivalent because _____

_____

_____.

2.

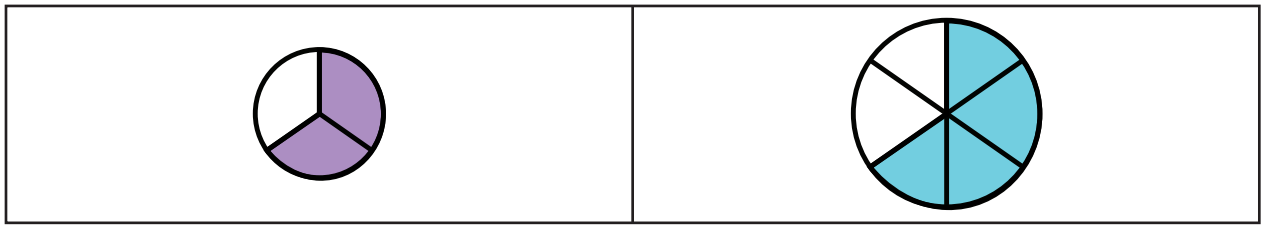

Explanation: The fractions are equivalent because _____

_____

_____.

3.

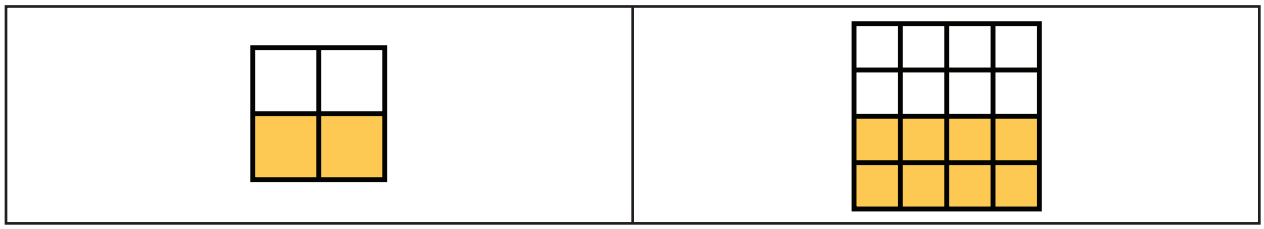

Explanation: The fractions are equivalent because _____

_____

_____.

© ThuVienTiengAnh.Com