Lattice Multiplication

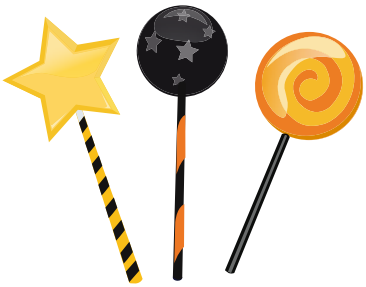

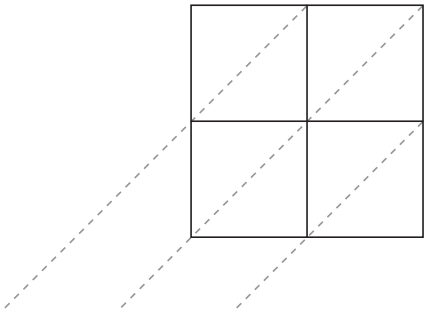

12 Children went trick-or-treating. Each child got 24 pieces of candy. How many pieces of candy did they have in all?

Answer _____

There are 28 children in Miss Becky's classroom. Miss Becky gave each child 1 cupcake, 5 candy corns and 10 chocolate candies. How many sweet treats did Miss Becky give out all together?

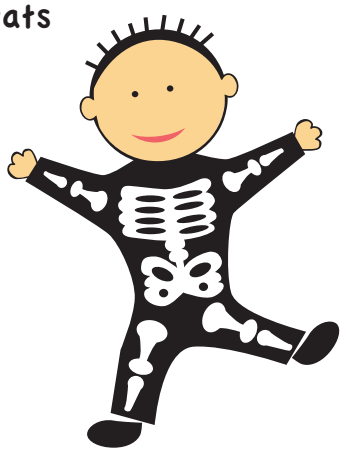

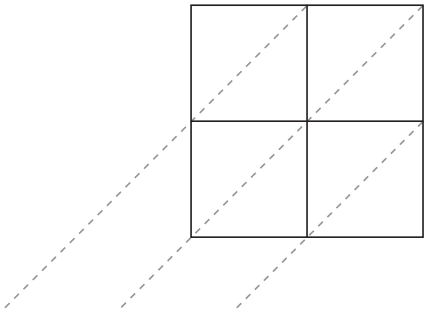

Answer _____

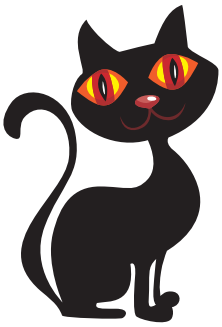

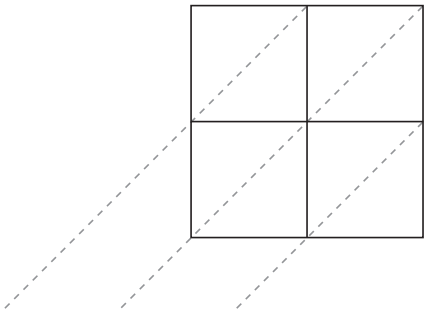

13 black cats each had 13 kittens! How many kittens were there?

Answer _____

© ThuVienTiengAnh.Com