Halloween Candy Word Problems

Use the number line to help you solve these word problems.

Amy, Brook and Nathan went out trick or treating together on Halloween. Lets find out how many candies each one collected.

1.

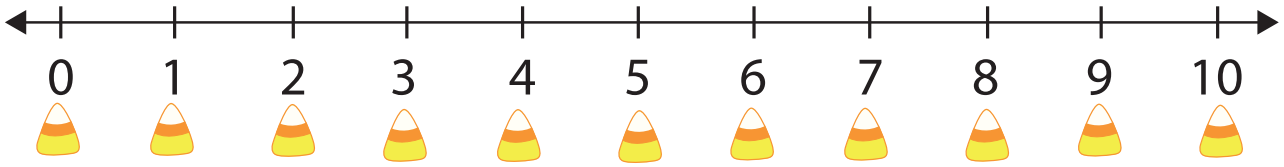

Amy collected 5 candies from the first house and 3 candies from the second house. How many did she collect in total ?

Answer: _____

2.

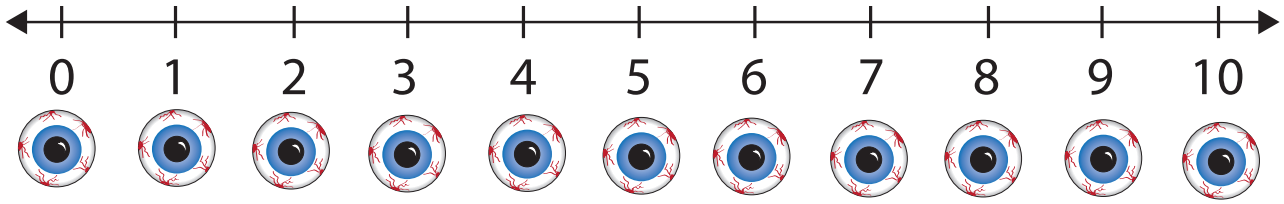

Brook collected 9 candies but she ate 2 candies on her way back home. How many candies is she left with?

Answer: _____

3.

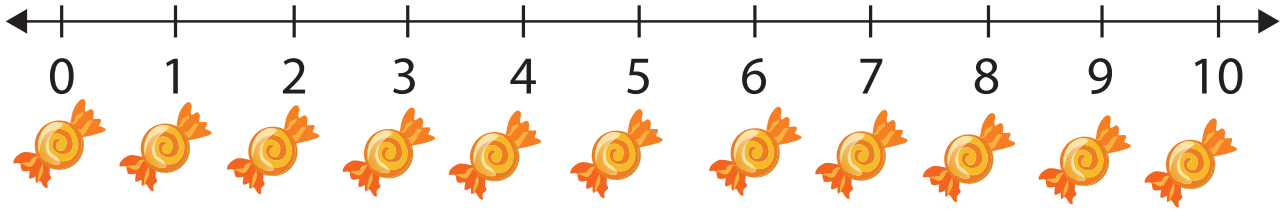

Nathan collected 6 candies from the 1st house and 4 from the second house. How many candies does he have in total ?

Answer: _____

© ThuVienTiengAnh.Com