Name _____ Date _____

HALLOWEEN HAVOC

Integer Addition and Subtraction Puzzle

Find the value of each symbol. Each symbol has the same value across equations.

1. 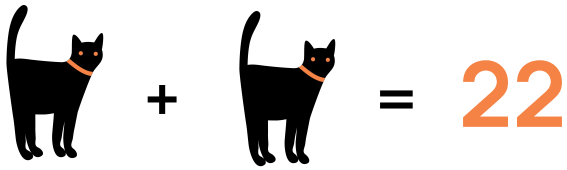

2. 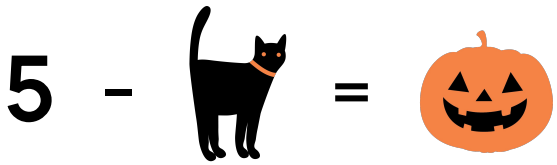

3. 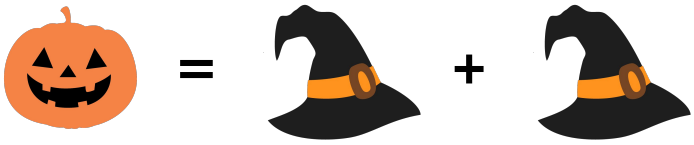

4. 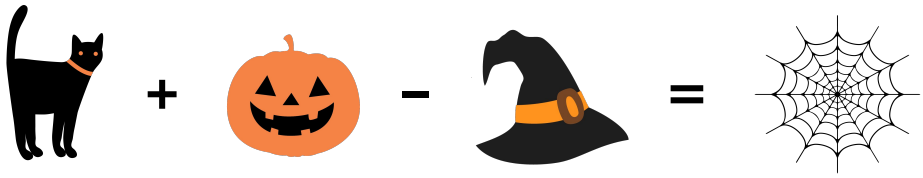

5. 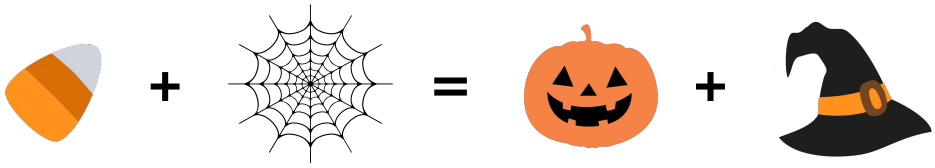

6. 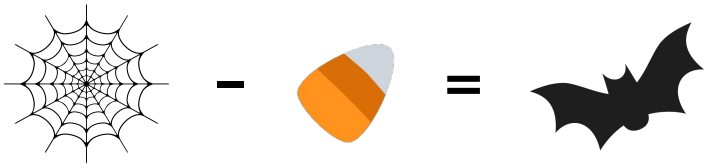

Write the value of each symbol.

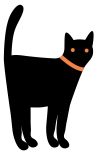 = _____ 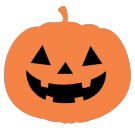 = _____ 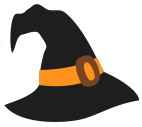 = _____

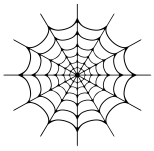 = _____ 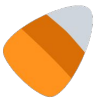 = _____ 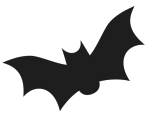 = _____

© ThuVienTiengAnh.Com