Candy Math

Word Problems Division

Its Hallooween next month and mom bought lots of candy to give out. She has asked us to find out the price of each candy. Can you help us with the math?

Number of items) Total Cost

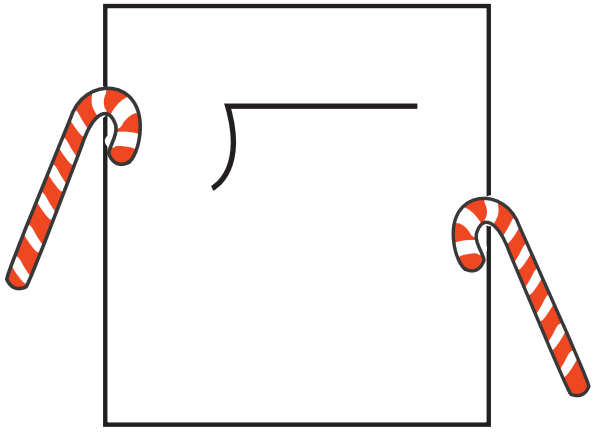

Mom bought 6 candy canes for 42 cents. How much does 1 candy cane cost?

Cost of 1 candy cane = _____

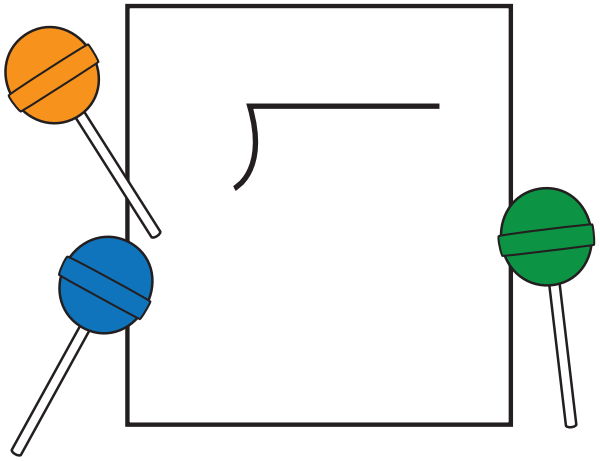

Jane had asked for lollypops, so mom bought 10 of them for 80 cents. How much does one cost?

Cost of 1 lollypop = _____

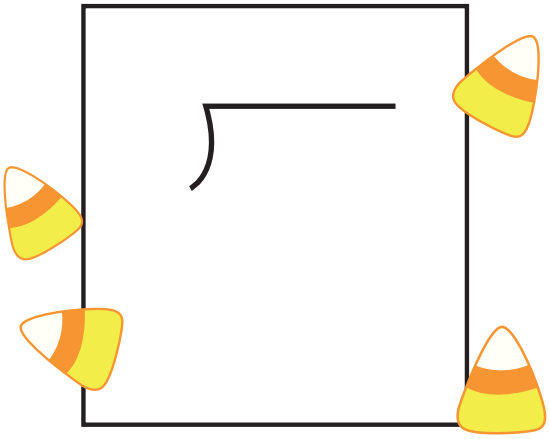

How could she miss candy cones. She bought 5 of them for 50 cents. How much does 1 cost?

Cost of 1 candy cone = _____

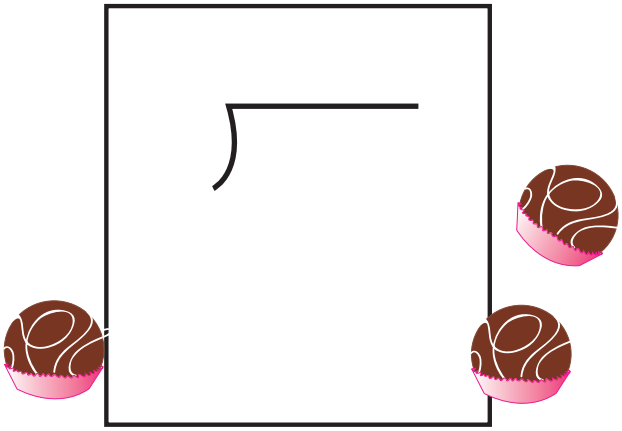

Finally she bought 3 chocolates for daddy for 30 cents. How much does one cost?

Cost of 1 chocolate = _____

© ThuVienTiengAnh.Com