On the Half Hour

Write in the missing time in word form. Use the word bank below to fill in the missing numbers.

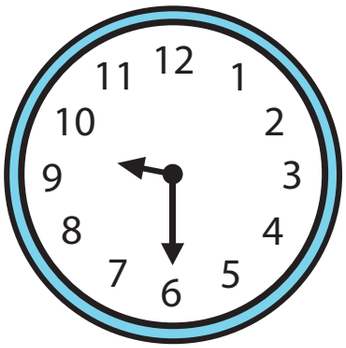

_____-thirty

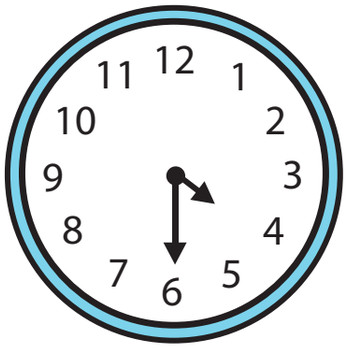

_____-thirty

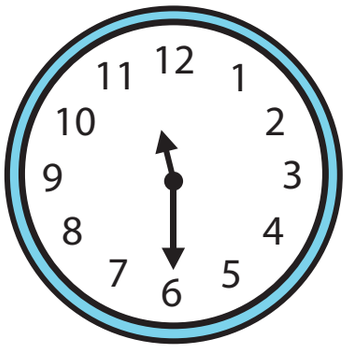

_____-thirty

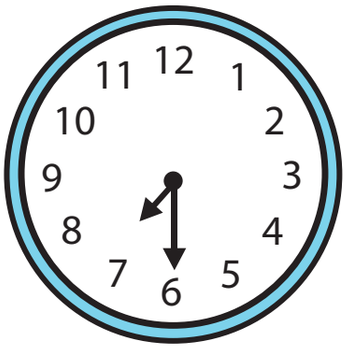

_____-thirty

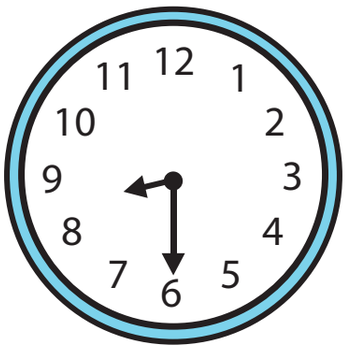

_____-thirty

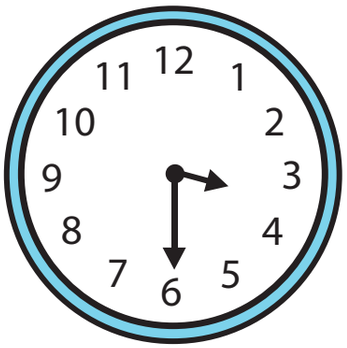

_____-thirty

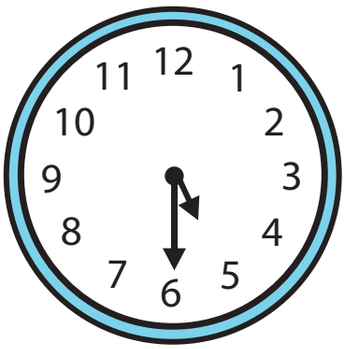

_____-thirty

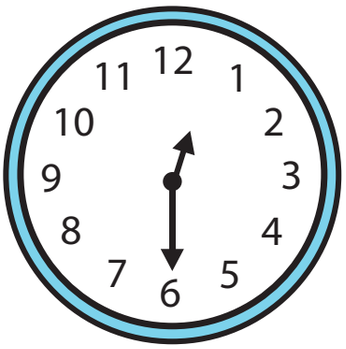

_____-thirty

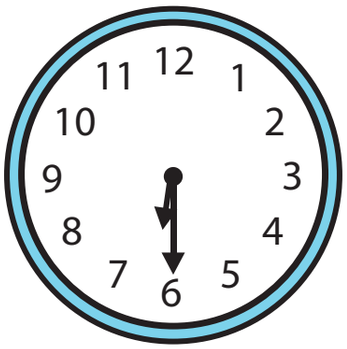

_____-thirty

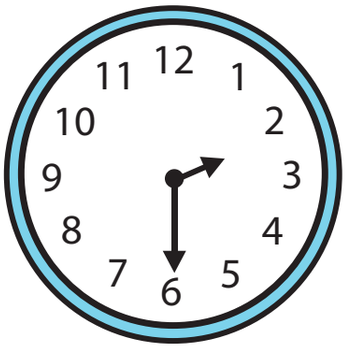

_____-thirty

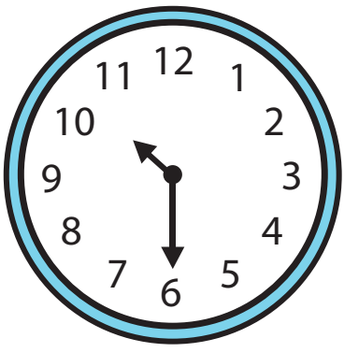

_____-thirty

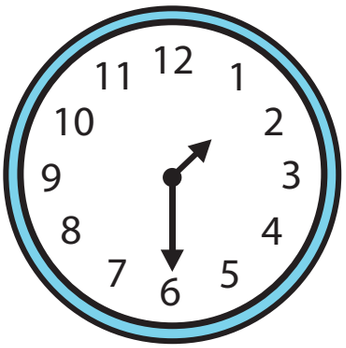

_____-thirty

nine	one	eight	four
three	five	two	six
seven	ten	eleven	twelve

© ThuVienTiengAnh.Com