Name: _____ Date: _____

# On the Half Hour:

## Telling Time with Clockwork Cat

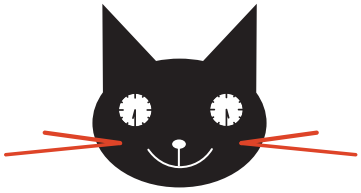

Directions: Write the time. The first problem has been done for you.

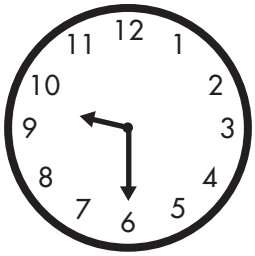

9:30

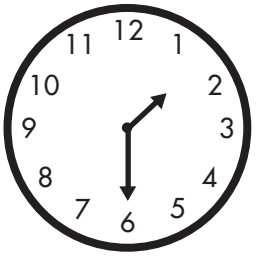

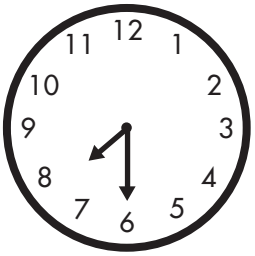

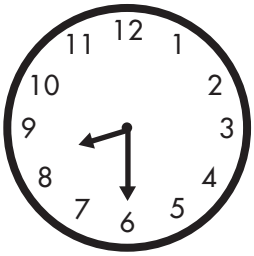

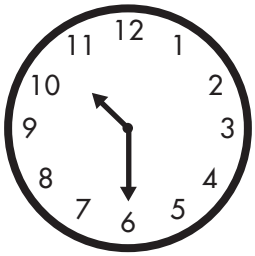

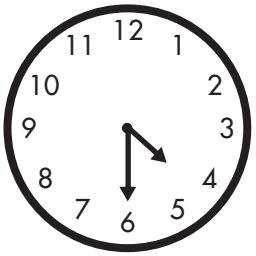

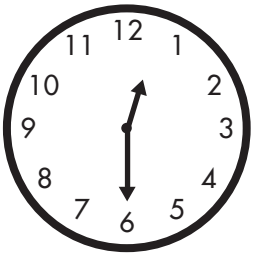

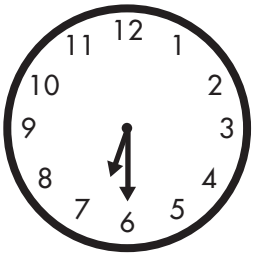

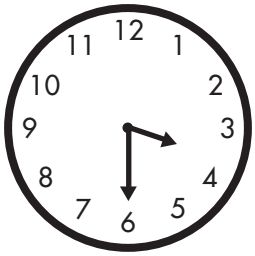

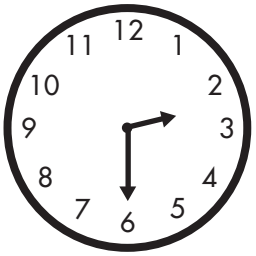

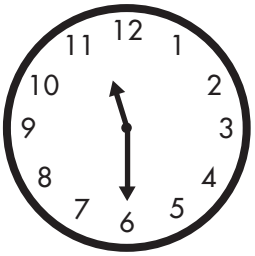

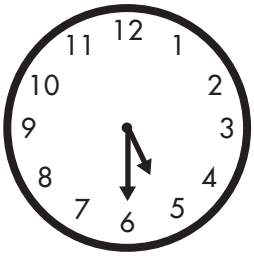

© ThuVienTiengAnh.Com