Name: _____ Date: _____

Equal Shares

Draw lines to divide the shapes into equal shares.

1.

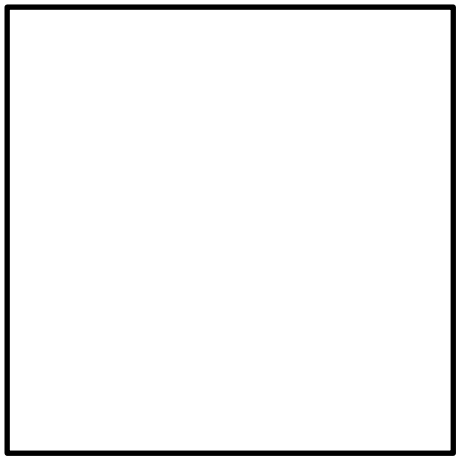

Divide the square into **4** equal shares.

2.

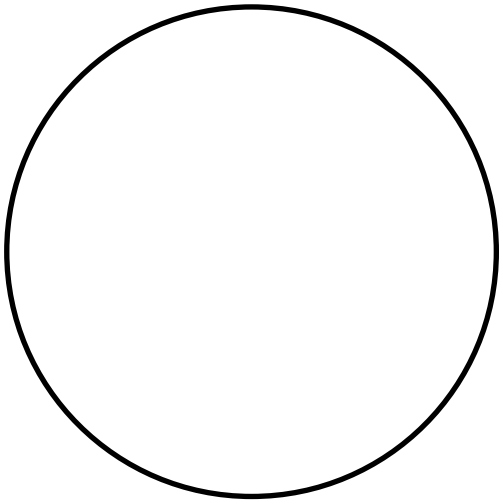

Divide the circle into **6** equal shares.

3.

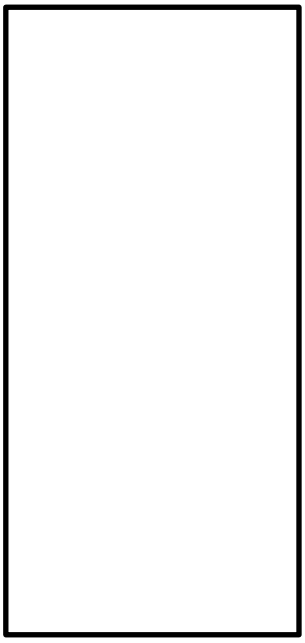

Divide the rectangle into **3** equal shares.

4.

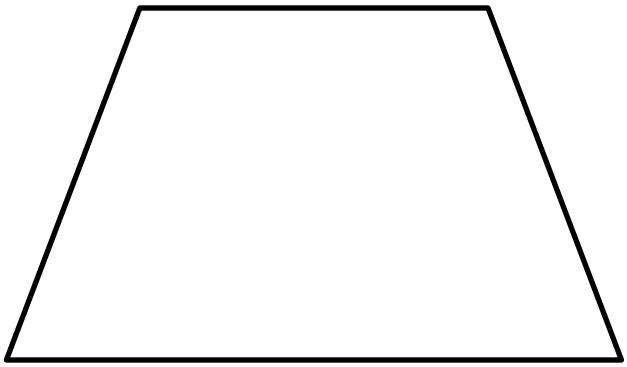

Divide the trapezoid into **2** equal shares.

© ThuVienTiengAnh.Com