Writing Fractions: $\frac{1}{2}$

Answer the questions below.

Example:

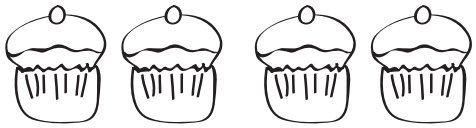

How many cupcakes are there?

4

What is $\frac{1}{2}$ of these cupcakes?

$\frac{1}{2}$ of 4 = 2

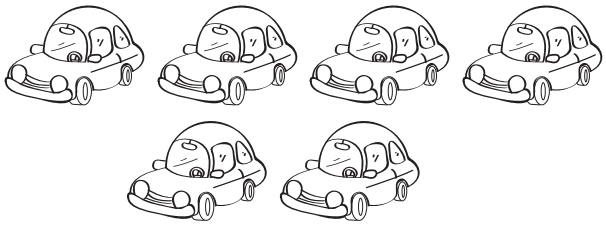

How many cars are there?

What is $\frac{1}{2}$ of these cars?

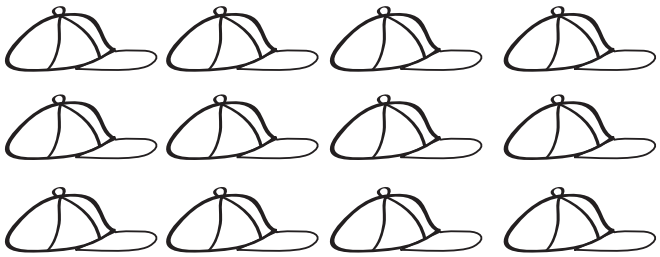

How many caps are there?

What is $\frac{1}{2}$ of these caps?

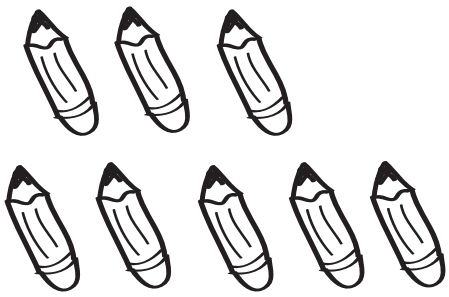

How many pencils are there?

What is $\frac{1}{2}$ of these pencils?

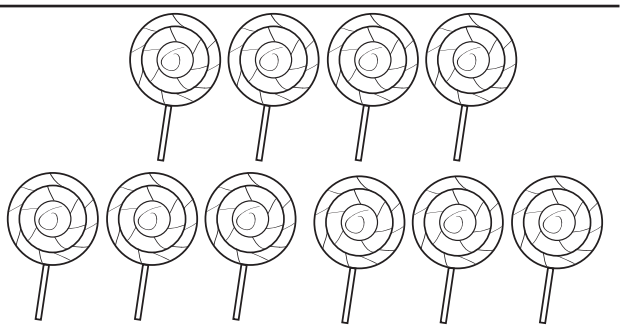

How many candies are there?

What is $\frac{1}{2}$ of these candies

© ThuVienTiengAnh.Com