Fraction Frenzy $\frac{1}{4}$

One fourth of a whole is one part of 4 equal parts.
Circle the pizza that is divided into fourths.

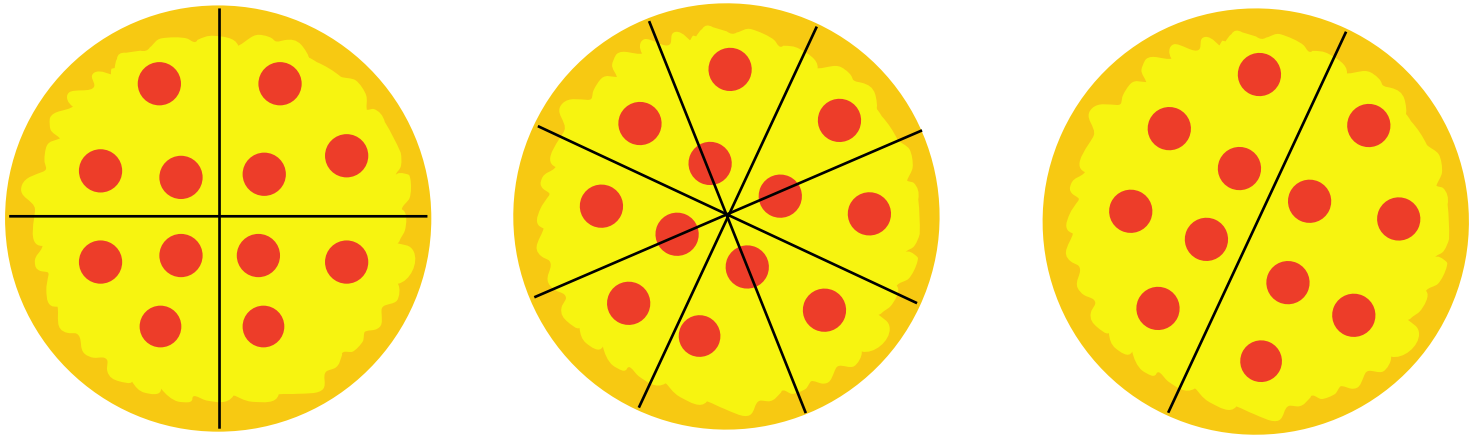

Color in one fourth of each shape.

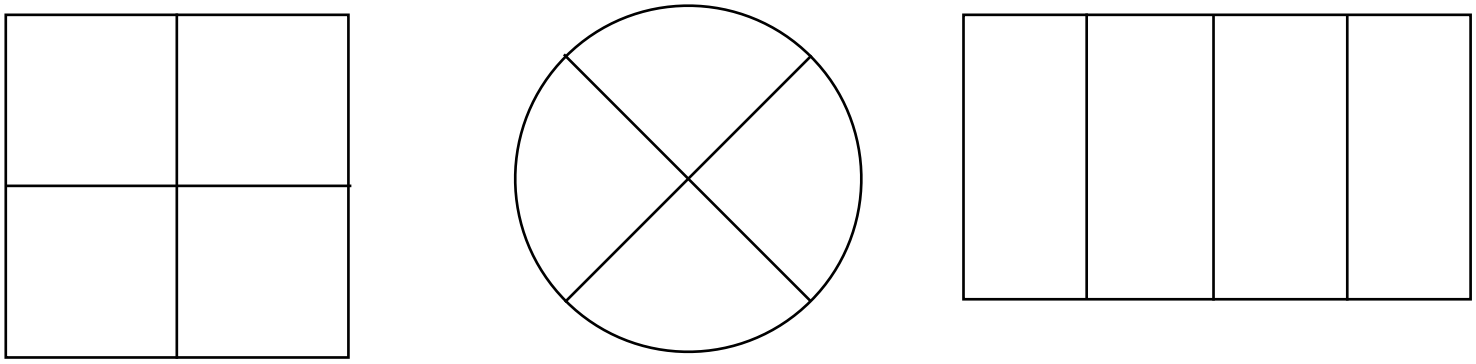

Divide these shapes into fourths.

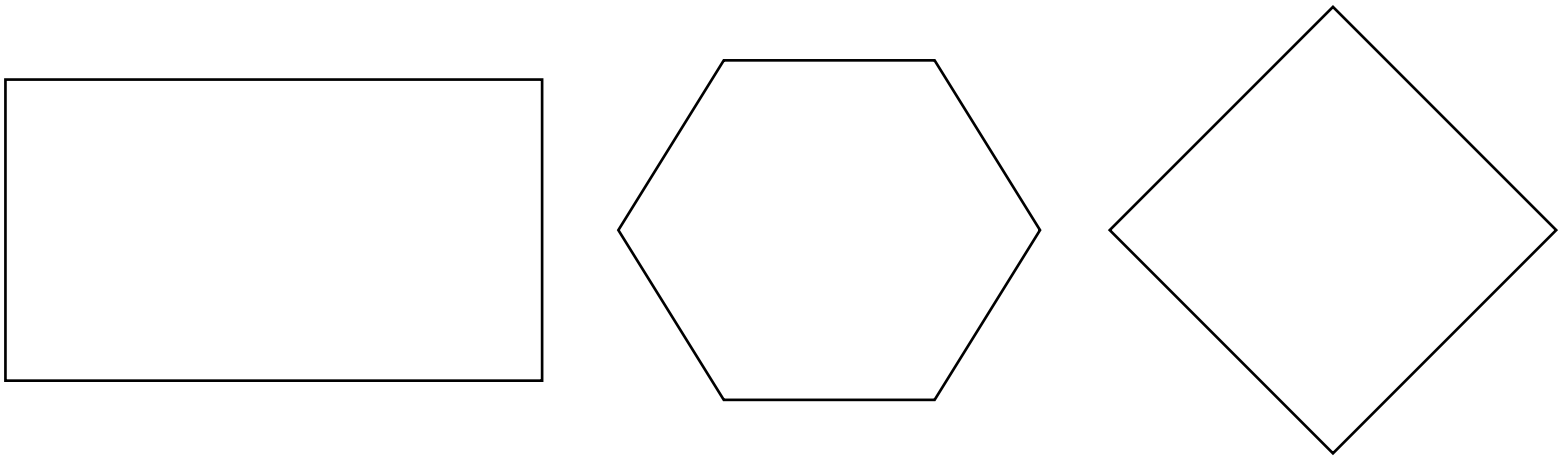

© ThuVienTiengAnh.Com