FEED RUBY!

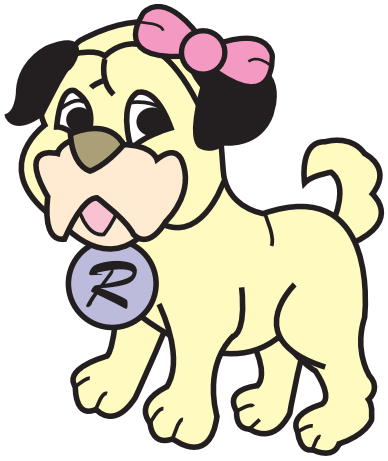

Fill up Ruby's tummy by circling just the right amount of treats below.

Feed Ruby **1/4** of a bowl of food.

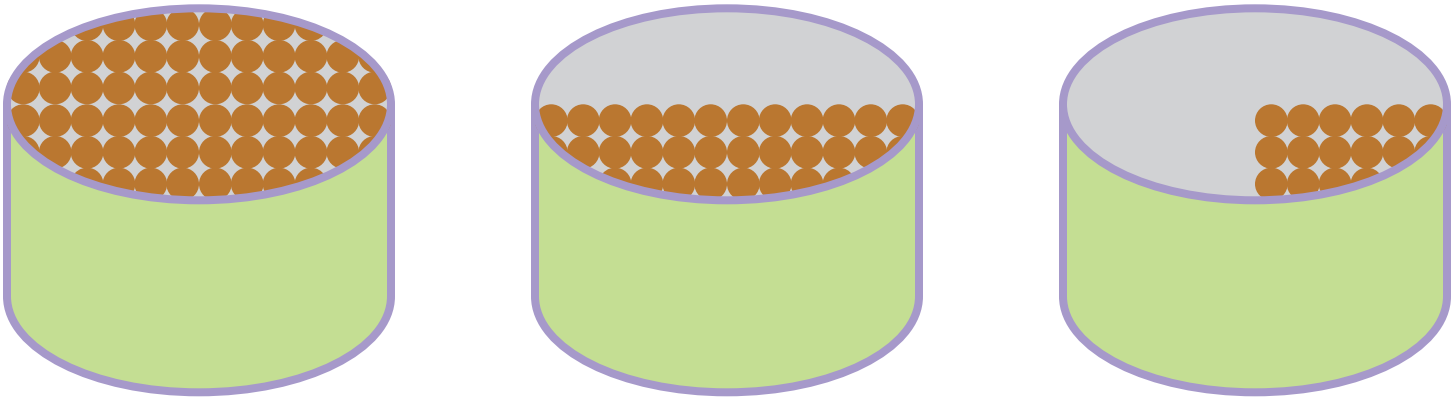

Pour Ruby **3/4** of a glass of water.

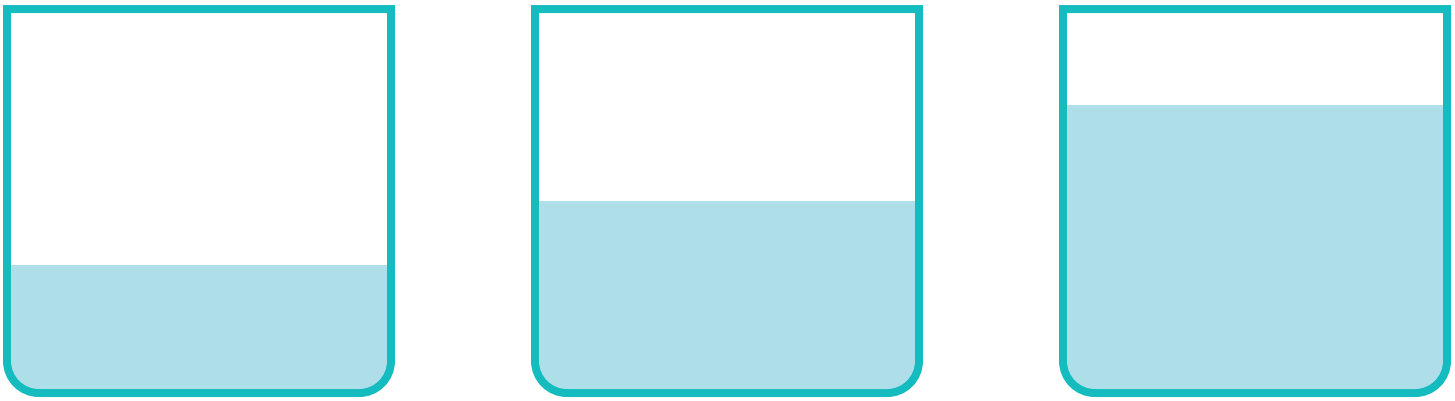

Give Ruby **2/3** of a box of dog biscuits.

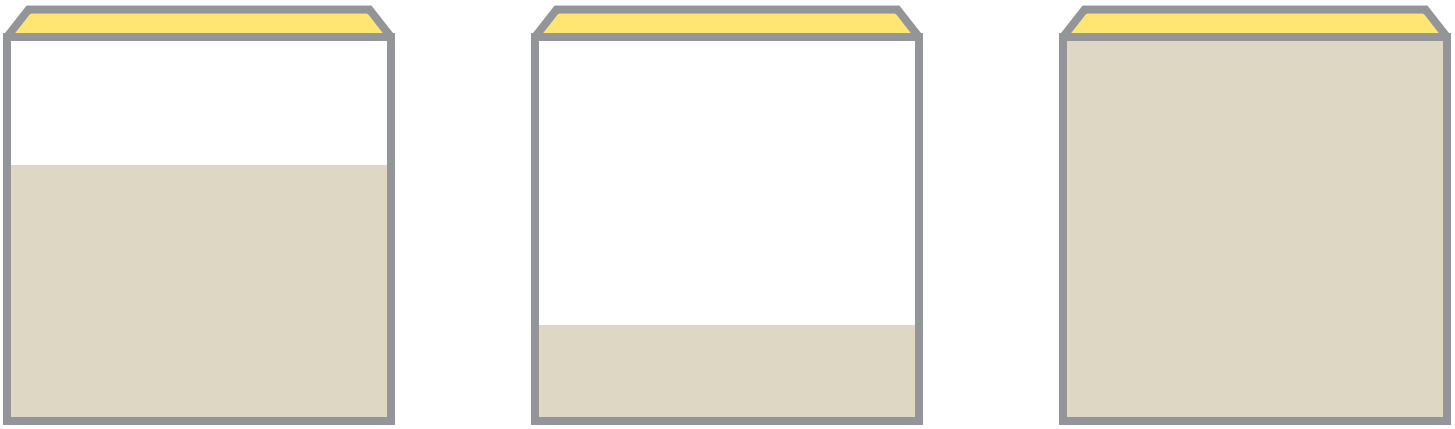

© ThuVienTiengAnh.Com