FEED ROXY!

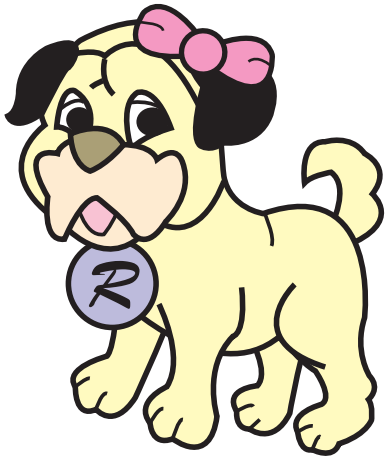

Fill up Roxy's tummy by circling just the right amount of treats below.

Feed Roxy **1/4** of a bowl of food.

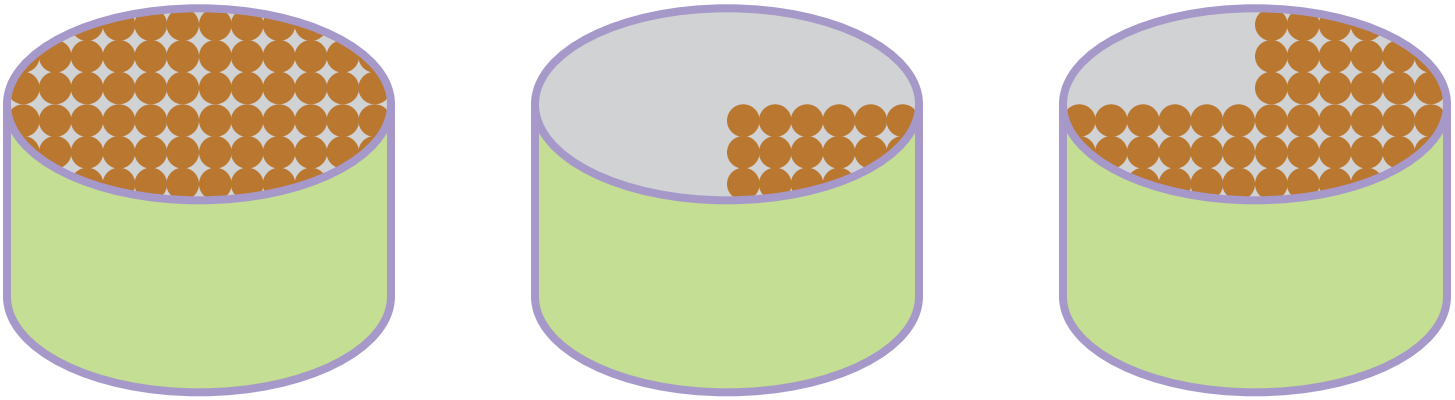

Pour Roxy **1/2** of a glass of water.

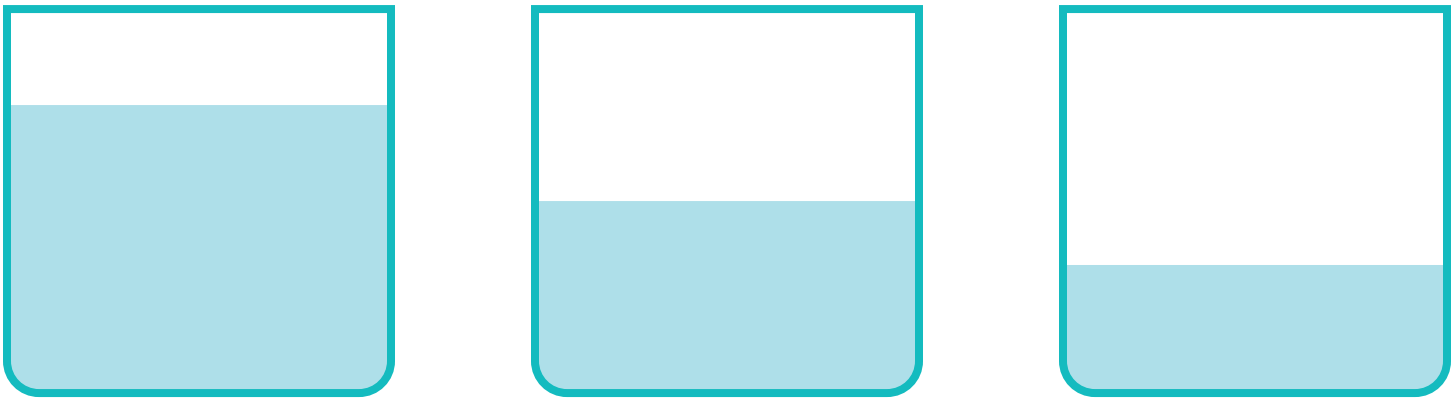

Give Roxy **2/3** of a box of dog biscuits.

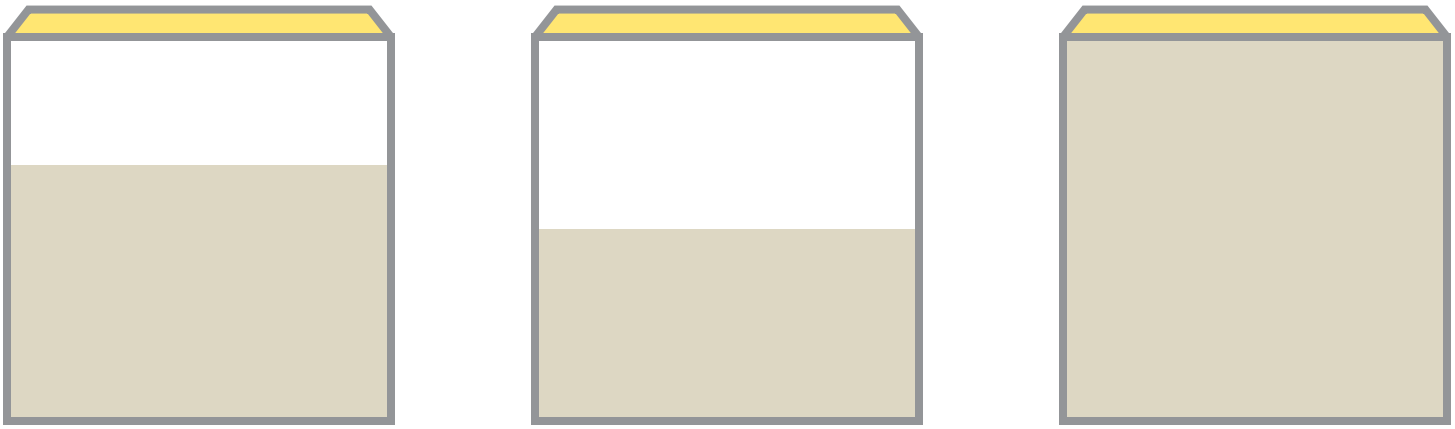

© ThuVienTiengAnh.Com