FEED MAX!

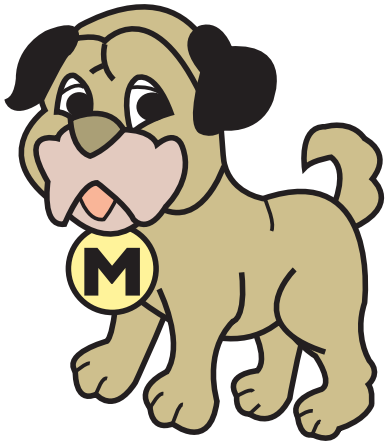

Fill up Max's tummy by circling just the right amount of treats below.

Feed Max **3/4** of a bowl of food.

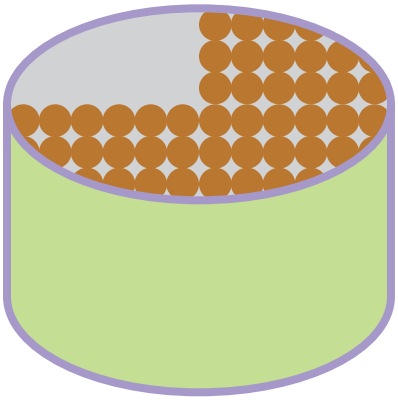

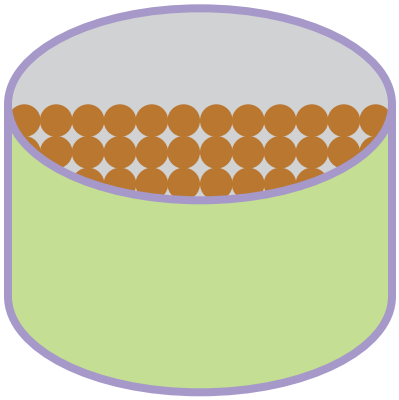

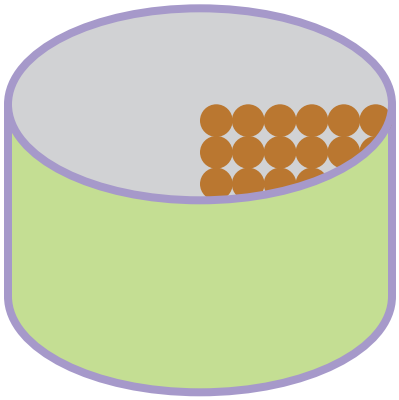

Pour Max **1/2** of a glass of water.

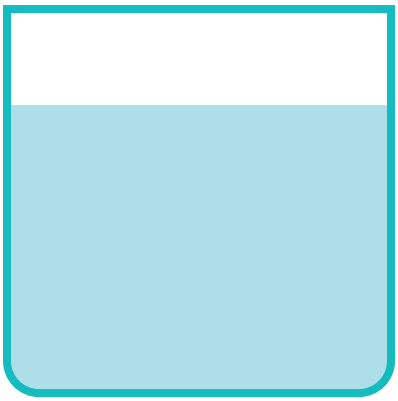

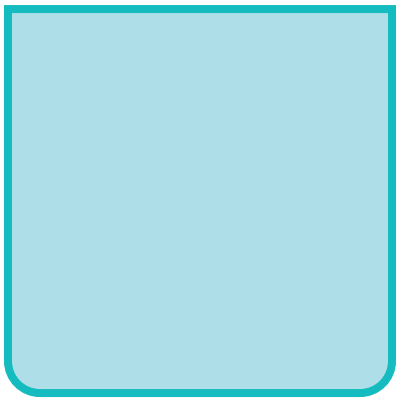

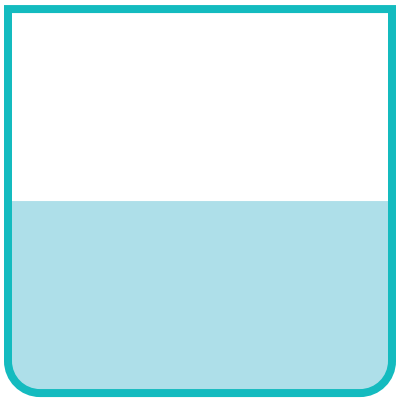

Give Max **2/3** of a box of dog biscuits.

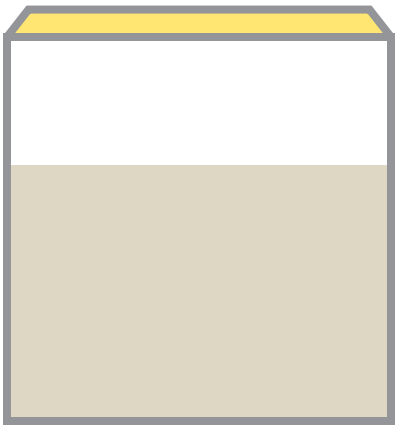

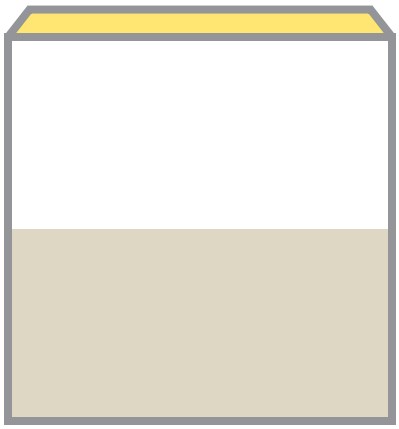

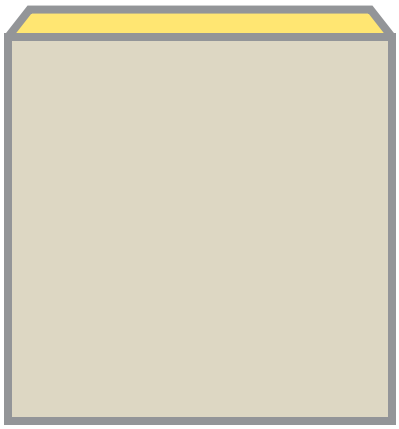

© ThuVienTiengAnh.Com