FEED JACK!

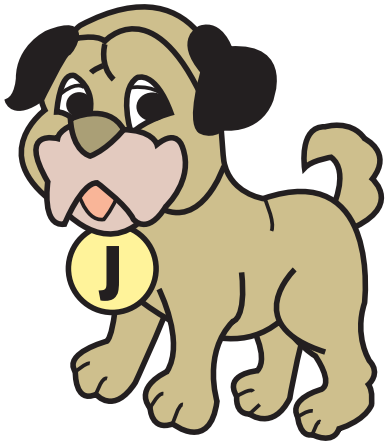

Fill up Jack's tummy by circling just the right amount of treats below.

Feed Jack **1/4** of a bowl of food.

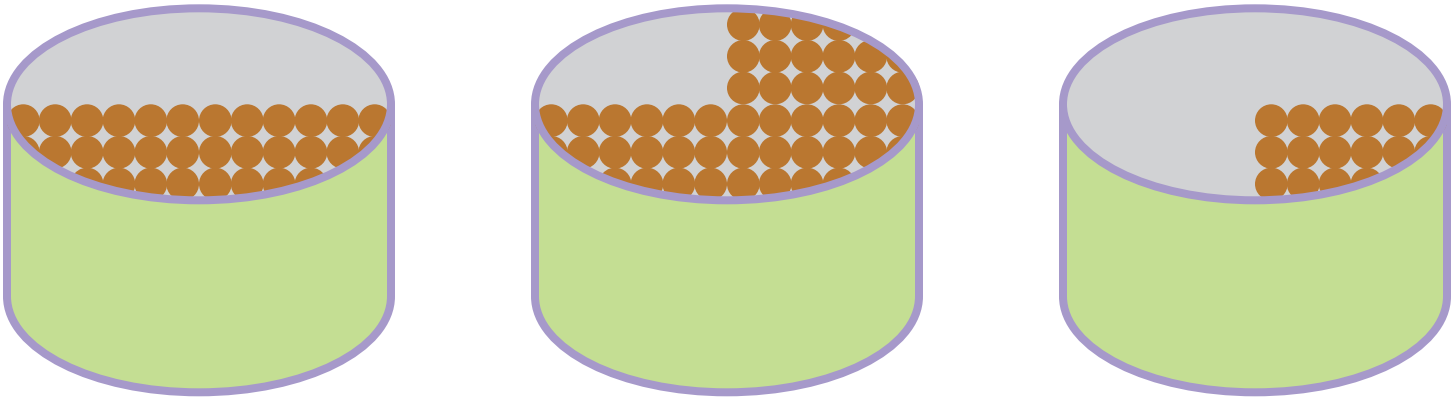

Pour Jack **3/4** of a glass of water.

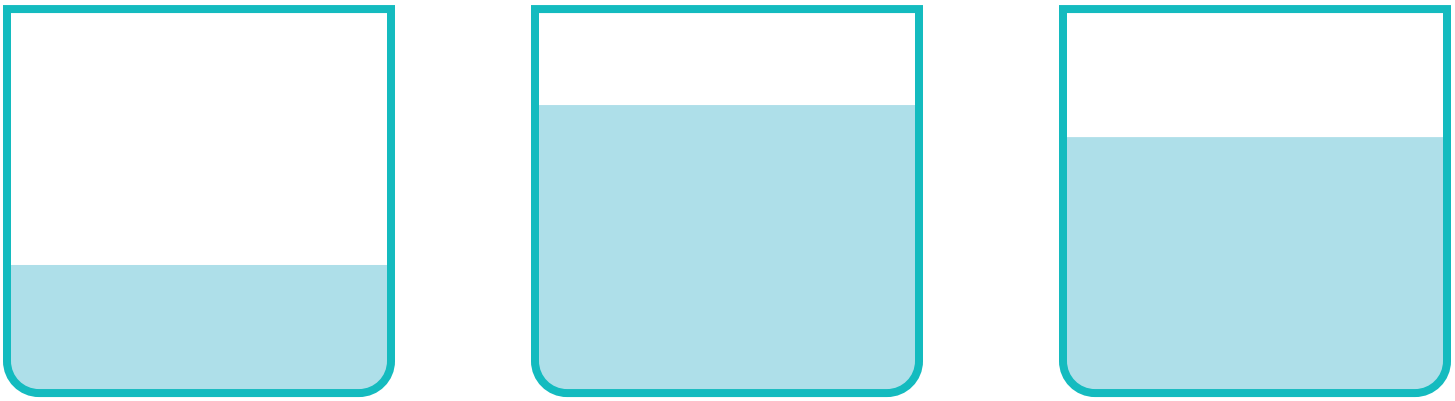

Give Jack **2/3** of a box of dog biscuits.

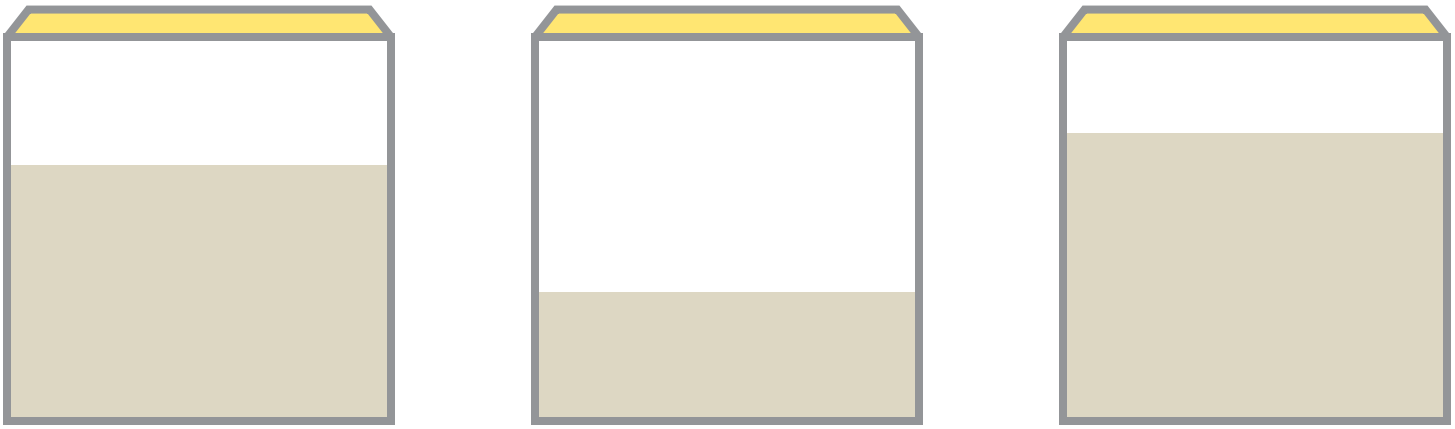

© ThuVienTiengAnh.Com