Flower Addition

How many of each flower do you see?
Add them up and write the number in the box!

4

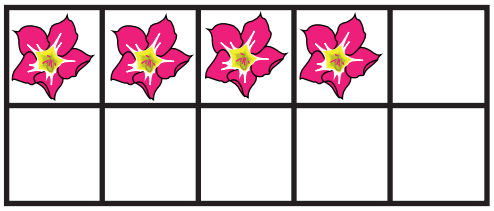

+

10

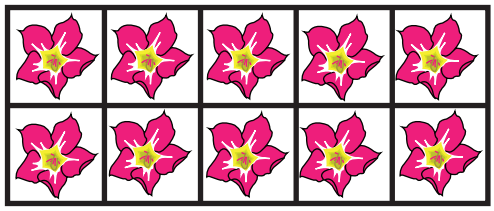

=

7

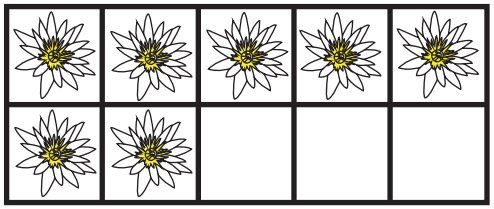

+

5

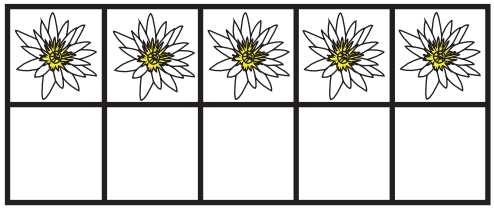

=

3

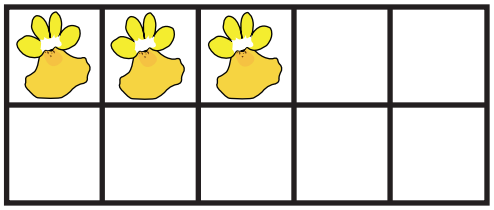

+

8

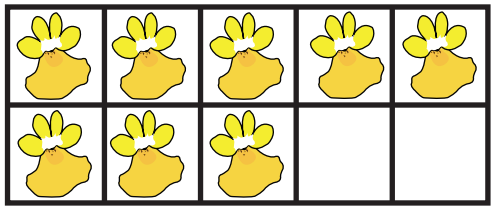

=

6

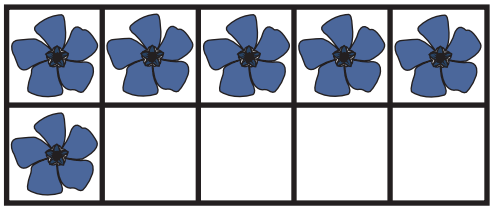

+

5

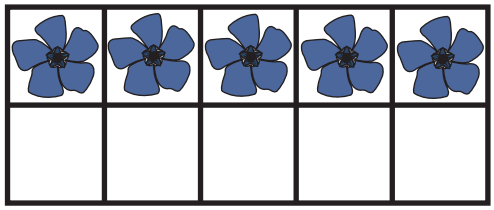

=

© ThuVienTiengAnh.Com