1st Grade

Coin Match

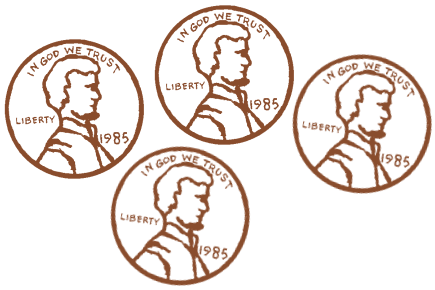

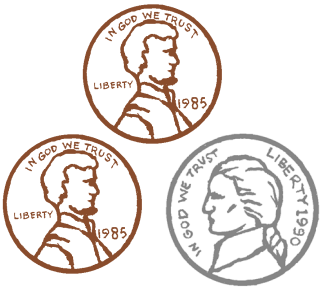

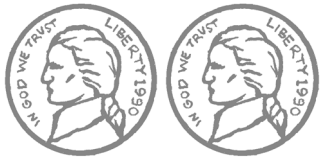

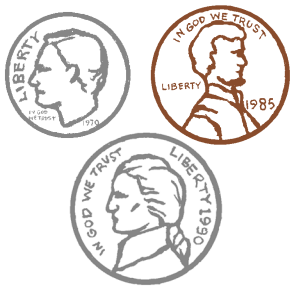

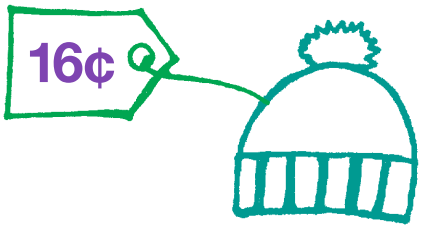

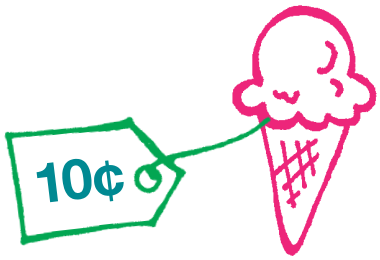

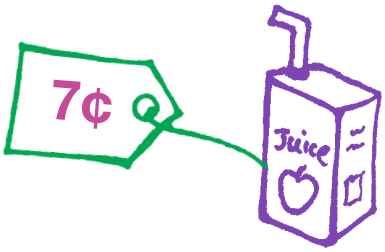

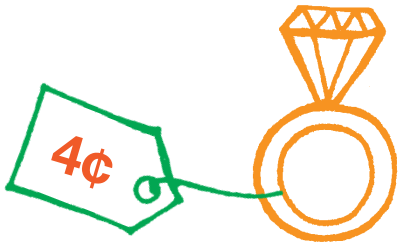

Draw a line from one side to the other to match equal amounts of money.

Bonus Question: How many pennies are on this entire page?

© ThuVienTiengAnh.Com