Name: _____ Date: _____

Finish the Polygon Challenge

1. Draw two congruent polygons.

2. Draw an irregular polygon and label it.

_____

3. Draw a regular polygon and label it.

_____

4. What kind of shape has five sides of equal length?

5. Finish the following regular polygons below.

A.

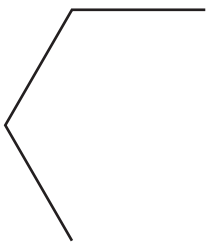

B.

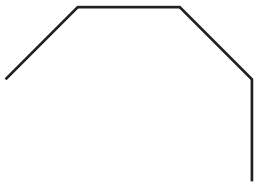

C.

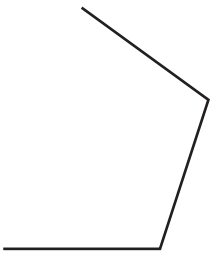

© ThuVienTiengAnh.Com