Name _____ Date _____

Fractions Practice: Equivalent Fractions

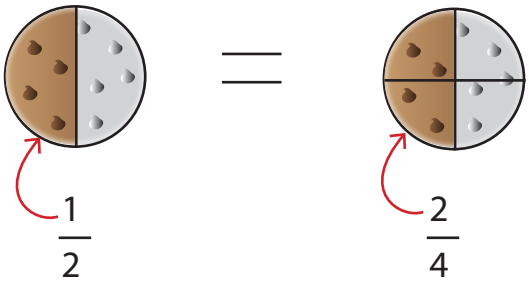

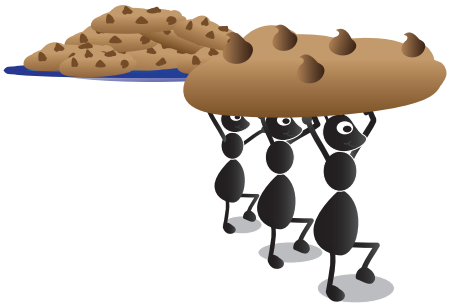

Color the cookie to show the equivalent fraction.
Write out the fraction each picture shows.

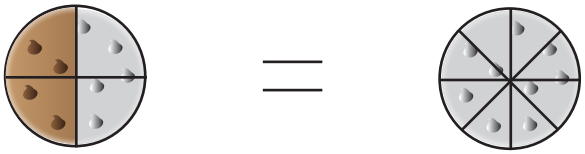

1. _____ = _____

Color each shape to show an equivalent fraction.
Write the fraction each shape shows.

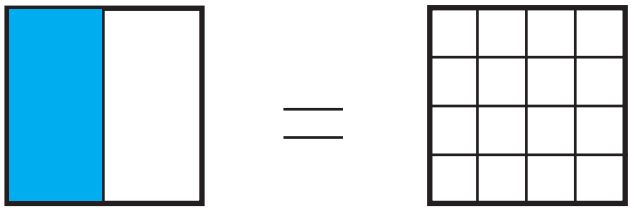

2. _____ = _____

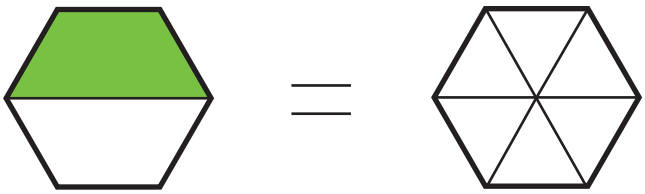

3. _____ = _____

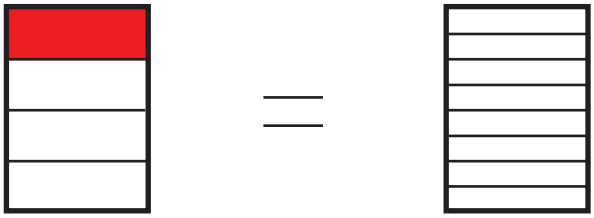

4. _____ = _____

© ThuVienTiengAnh.Com