Name _____ Date _____

Equivalent Fractions: Which One Doesn't Belong?

Directions: Circle the picture that does not belong with the other three picture. Then, write an explanation to express why it does not belong.

1.

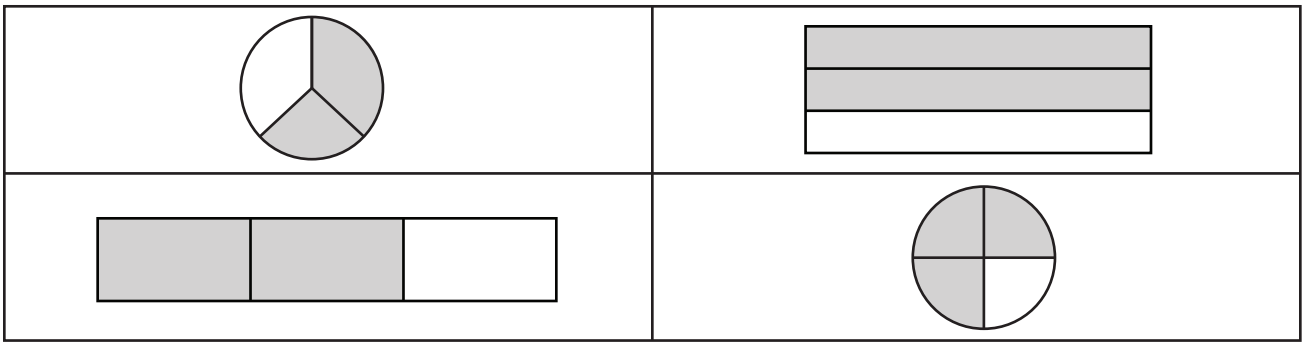

Explanation/Drawing: The three pictures belong together because _____

_____, but the circled picture does not belong because

_____.

2.

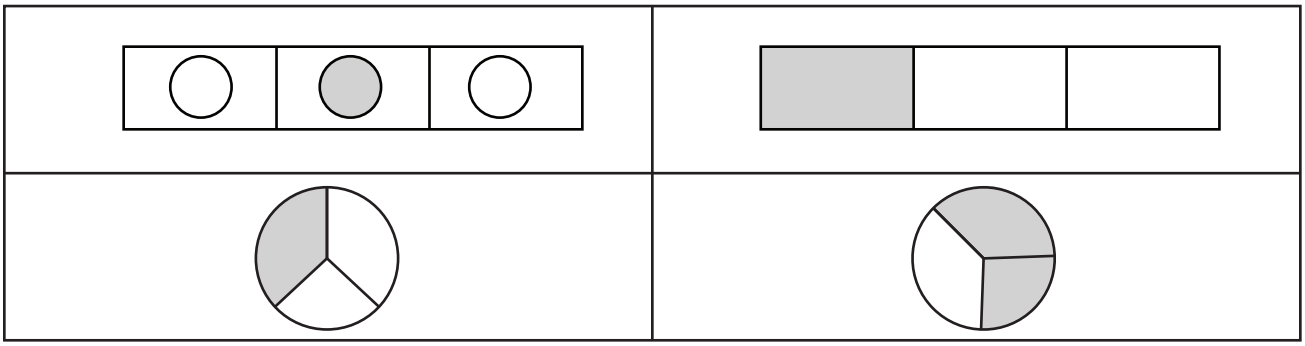

Explanation/Drawing: The three pictures belong together because _____

_____, but the circled picture does not belong because

_____.

© ThuVienTiengAnh.Com

Name _____ Date _____

Equivalent Fractions: Which One Doesn't Belong?

3.

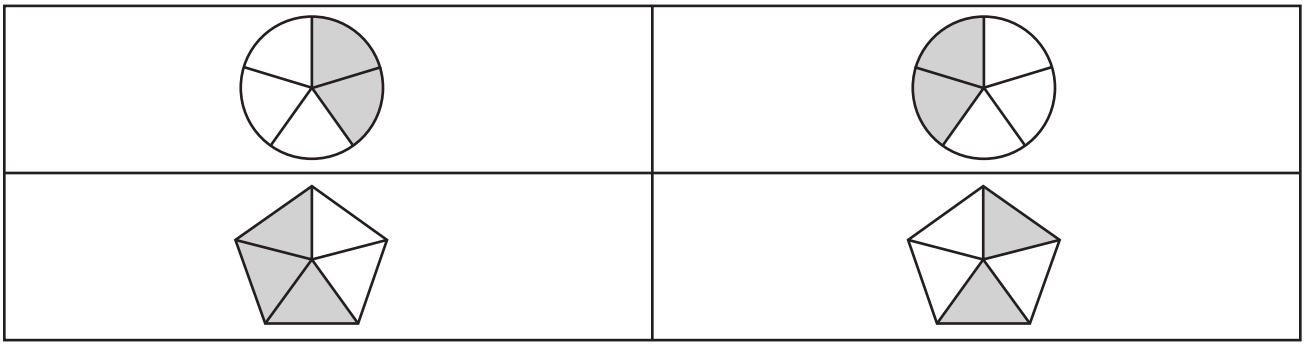

Explanation/Drawing: The three pictures belong together because _____

_____, but the circled picture does not belong because

_____.

4.

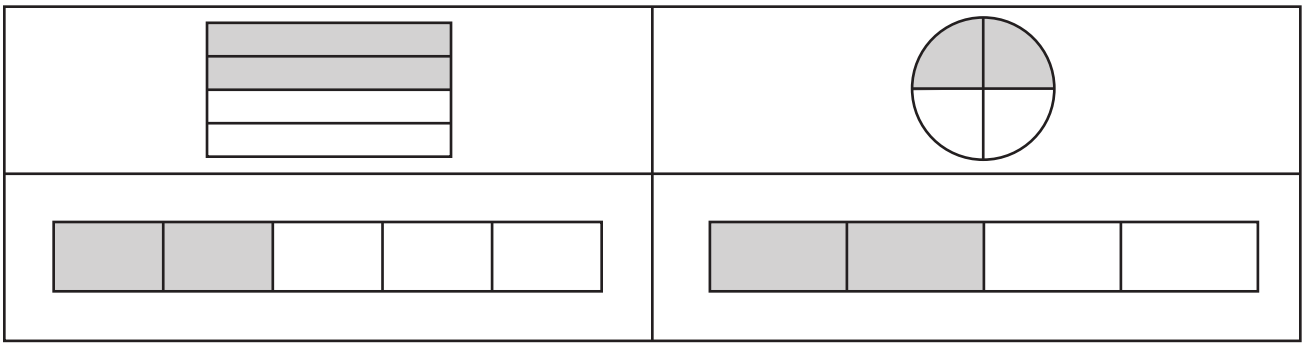

Explanation/Drawing: The three pictures belong together because _____

_____, but the circled picture does not belong because

_____.

© ThuVienTiengAnh.Com