Easter Subtraction

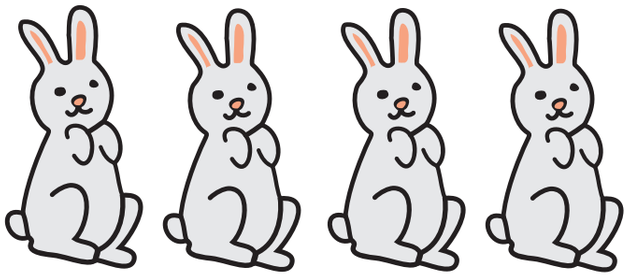

Count the Easter items below. Then cross out the number of items to subtract them. How many are there? Write the total in the box.

4 - 3 = ☐

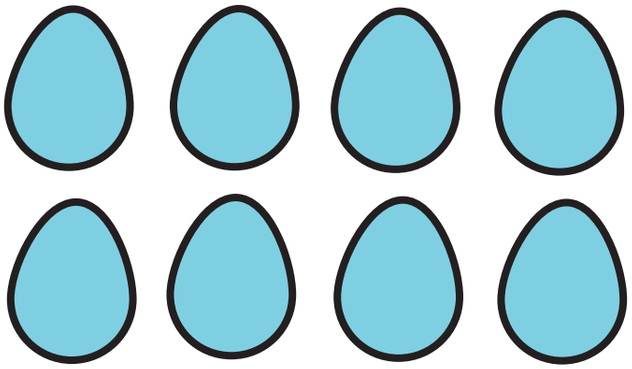

8 - 4 = ☐

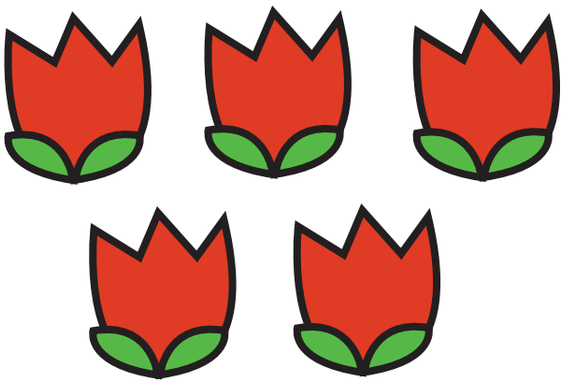

5 - 2 = ☐

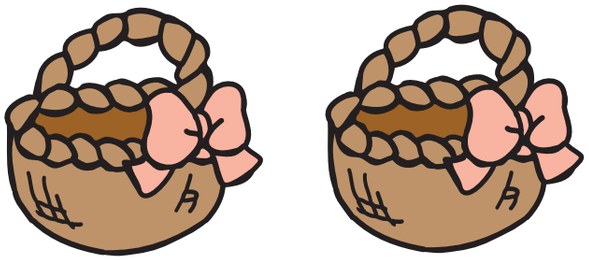

2 - 1 = ☐

© ThuVienTiengAnh.Com

Easter Subtraction

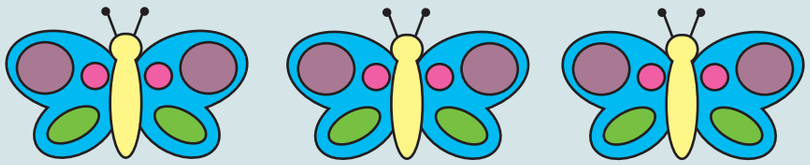

Count the animals below. Then cross out the number of items to subtract them. How many are there? Write the total in the box.

3 - 1 = ___

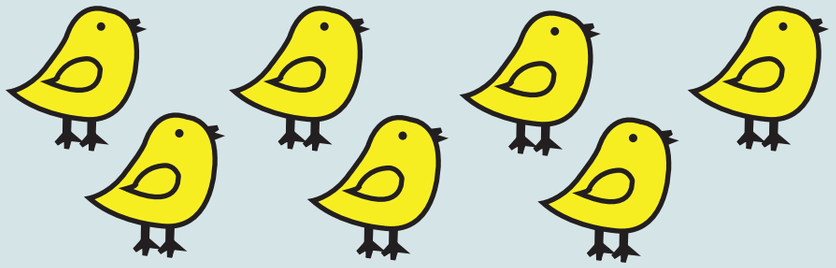

7 - 2 = ___

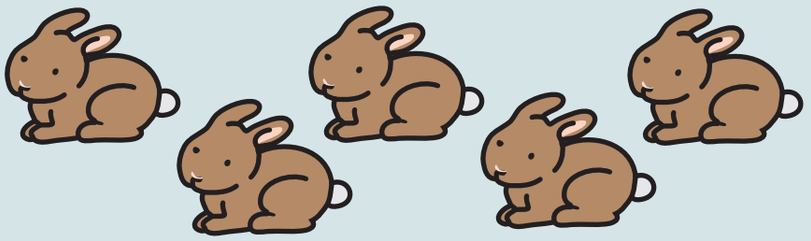

5 - 4 = ___

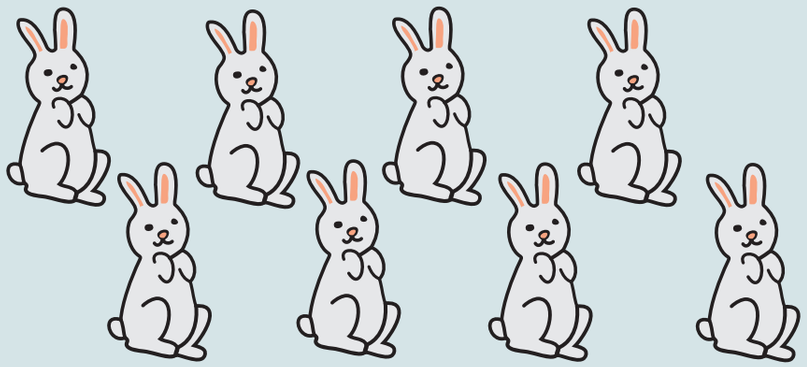

8 - 6 = ___

© ThuVienTiengAnh.Com

Easter Subtraction

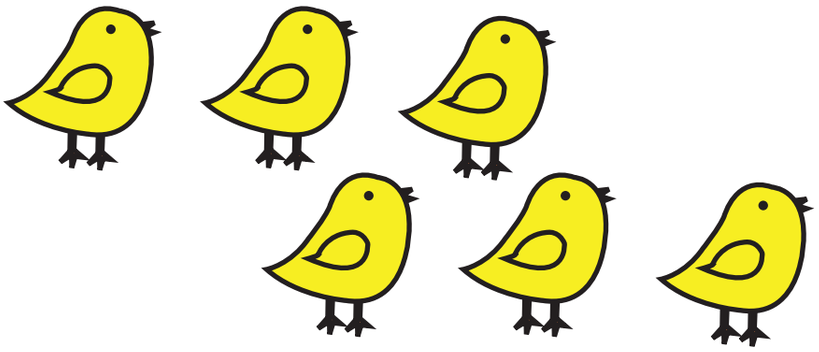

Count the Easter items below. Then cross out the number of items to subtract them. How many are there? Write the total in the box.

6 - 3 = ☐

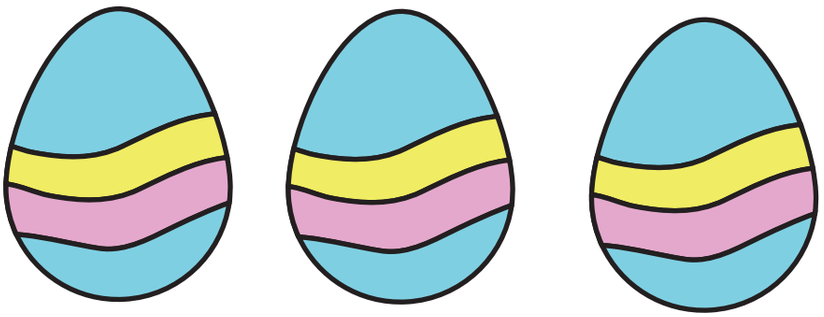

3 - 2 = ☐

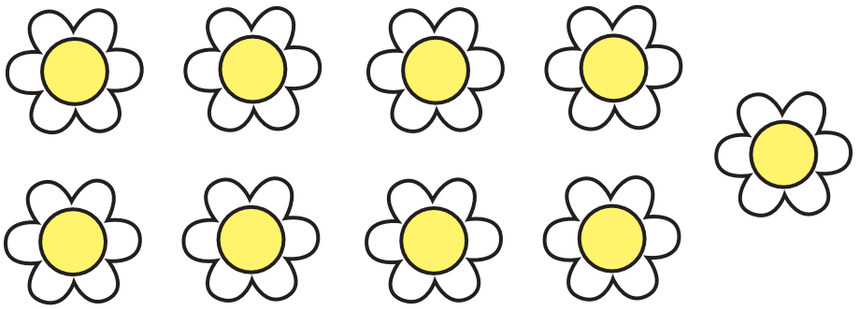

9 - 5 = ☐

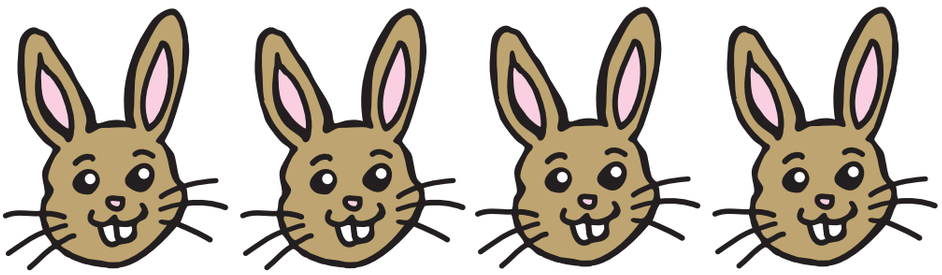

4 - 1 = ☐

© ThuVienTiengAnh.Com