Easter math

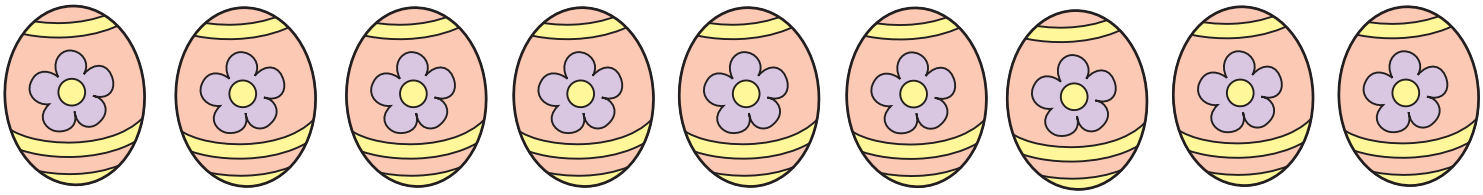

Cross out seven eggs to find out how many are left.

9 - 7 = _____

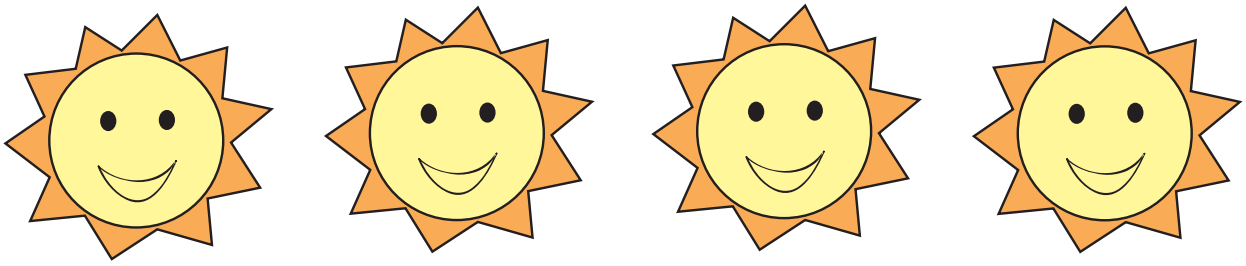

Cross out one sun to find out how many are left.

4 - 1 = _____

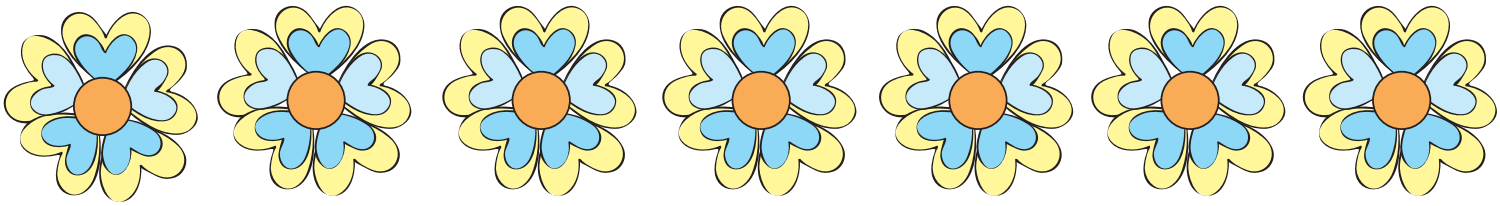

Cross out three flowers to find out how many are left.

7 - 3 = _____

© ThuVienTiengAnh.Com