Name _____ Date _____

# Draw Fractions on a Number Line

**Directions:** Show each fraction on the number line. The first one has been done for you.

$\frac{1}{2}$

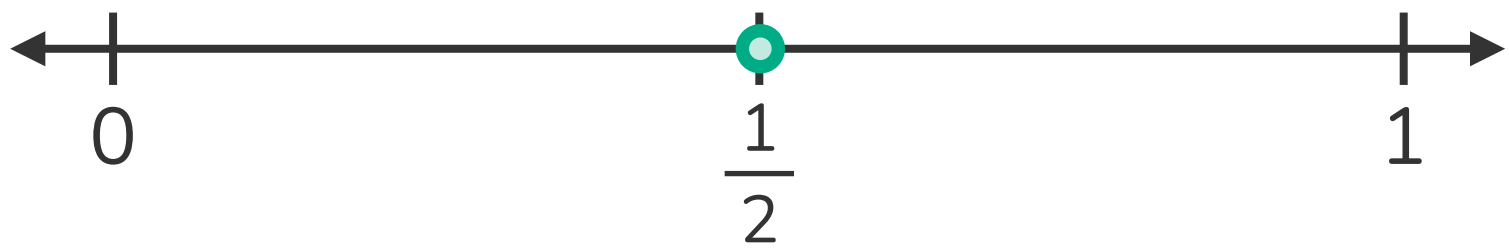


$\frac{1}{3}$

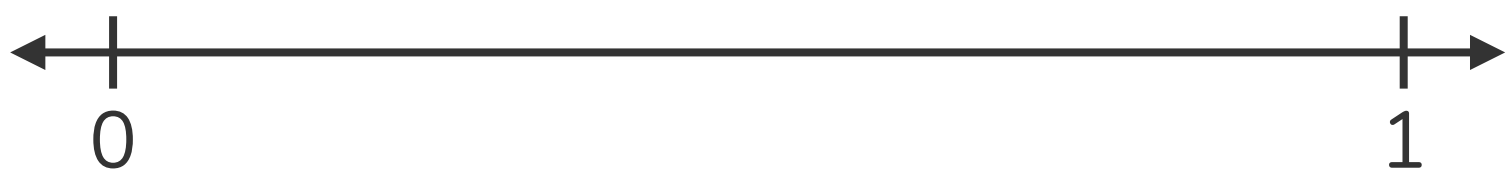


$\frac{3}{4}$

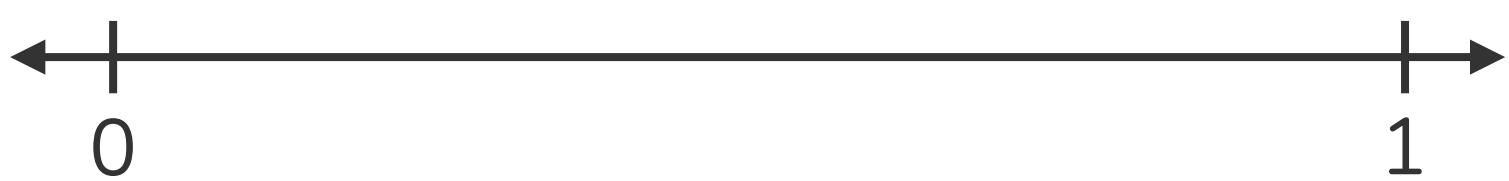


$\frac{4}{6}$

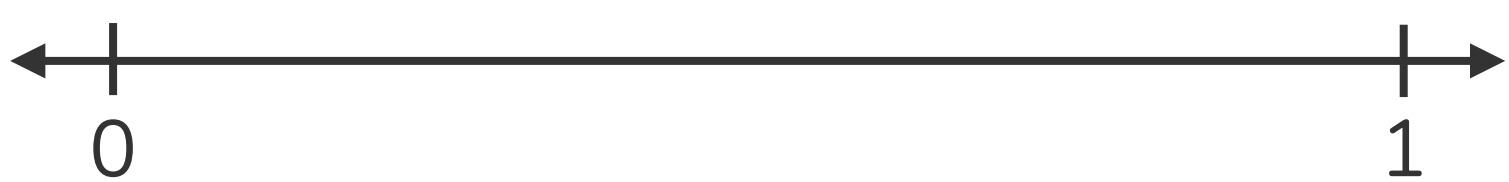


$\frac{7}{8}$

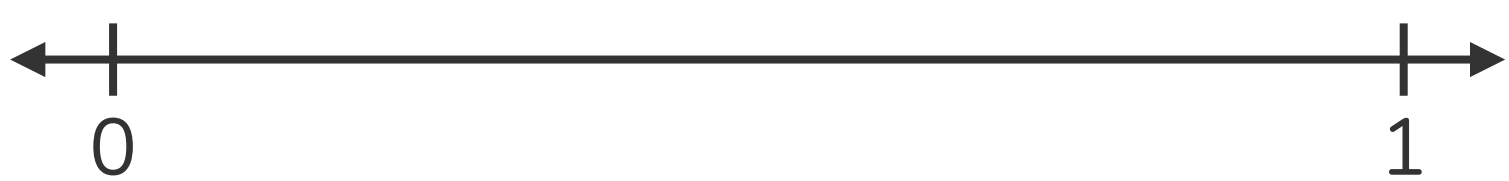


© ThuVienTiengAnh.Com