1st Grade

Math

Addition

Draw-Count-Add +

Read the questions below and draw the pictures. Then count your pictures to find the answer.

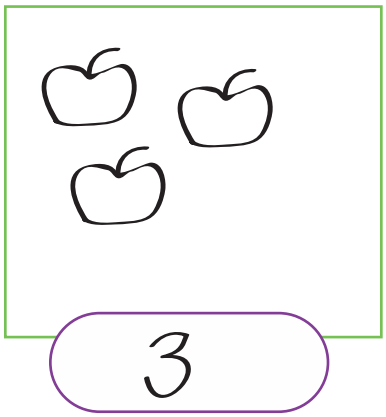

Mitsy has 3 apples and Sonia has 5 apples. How many apples are there in total?

+ ____ = ____

Timmy has 6 marbles and Randy has 4 marbles. How many marbles are there in total?

____ + ____ = ____

Troy has 7 eggs and Alex has 4 eggs. How many eggs are there in total?

____ + ____ = ____

© ThuVienTiengAnh.Com