Draw & Add

challenge

Read the questions below and draw the pictures. Then count your pictures to find the answer.

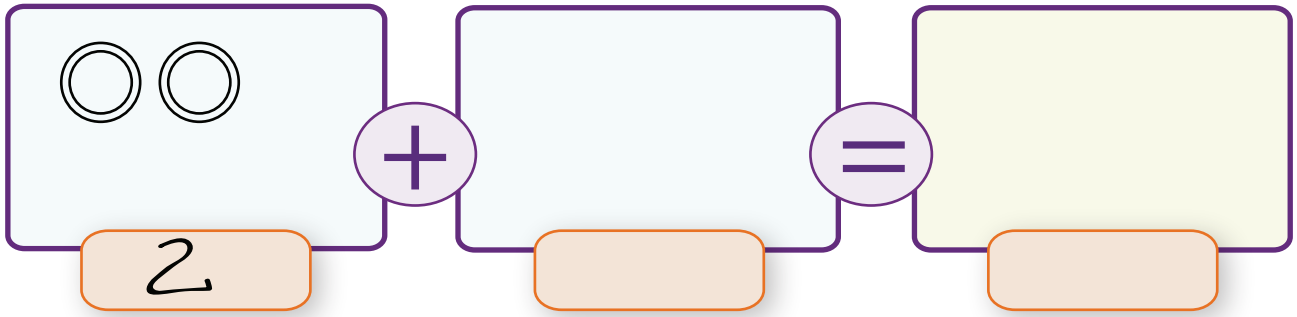

Wayne has 2 rings and Sara has 11 rings. How many rings are there in total?

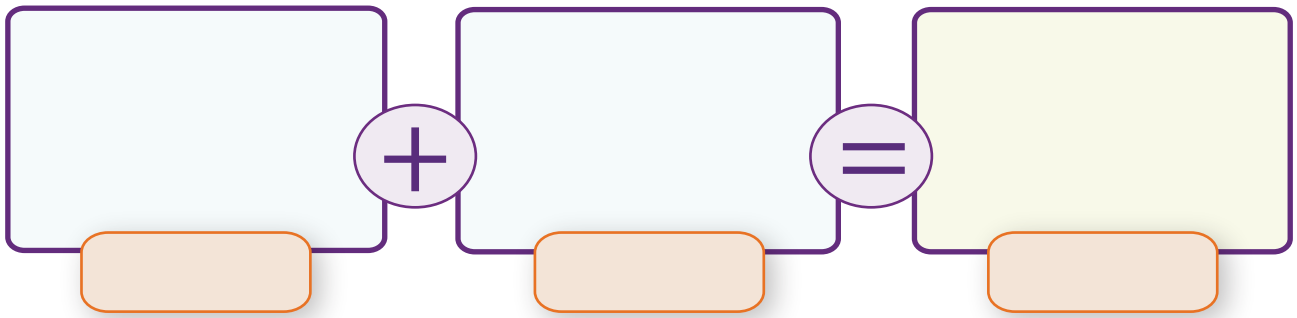

Tina has 5 pens and Chuck has 13 pens. How many pens are there in total?

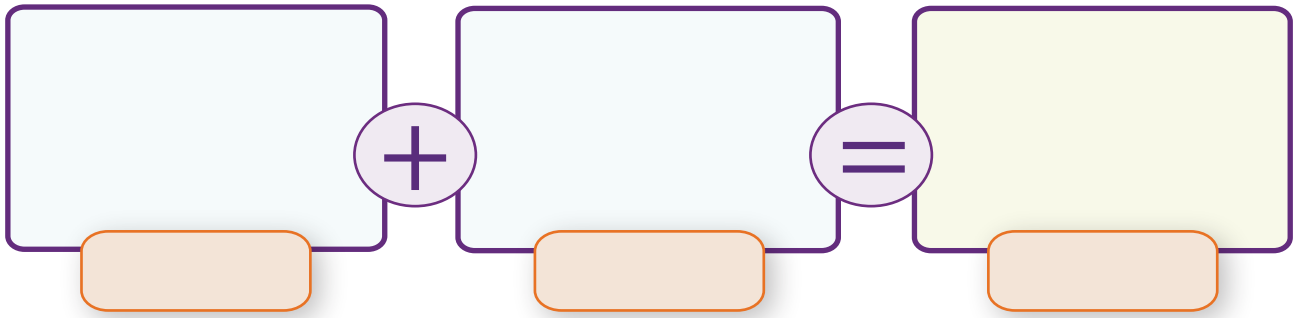

Luke has 6 candles and Troy has 15 candles. How many candles are there in total?

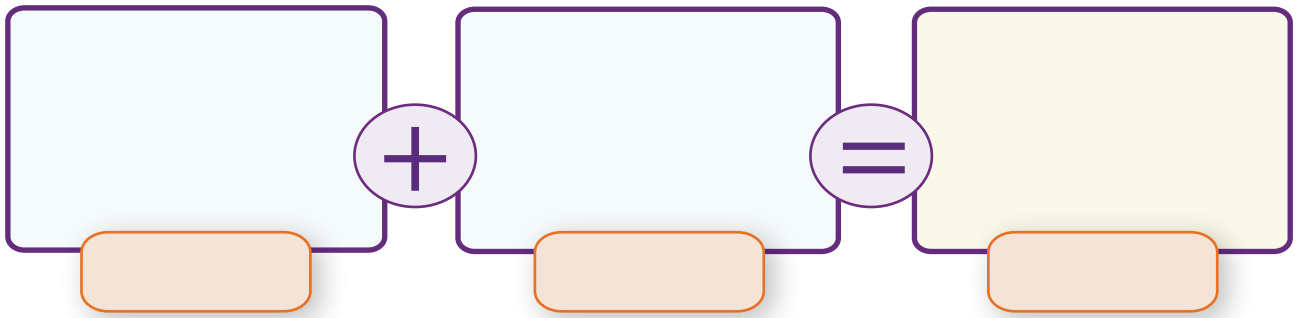

Judy has 4 dolls and Bo has 10 soldiers. How many toys are there in total?

© ThuVienTiengAnh.Com