Draw & Add

Read the questions below and draw the pictures. Then count your pictures to find the answer.

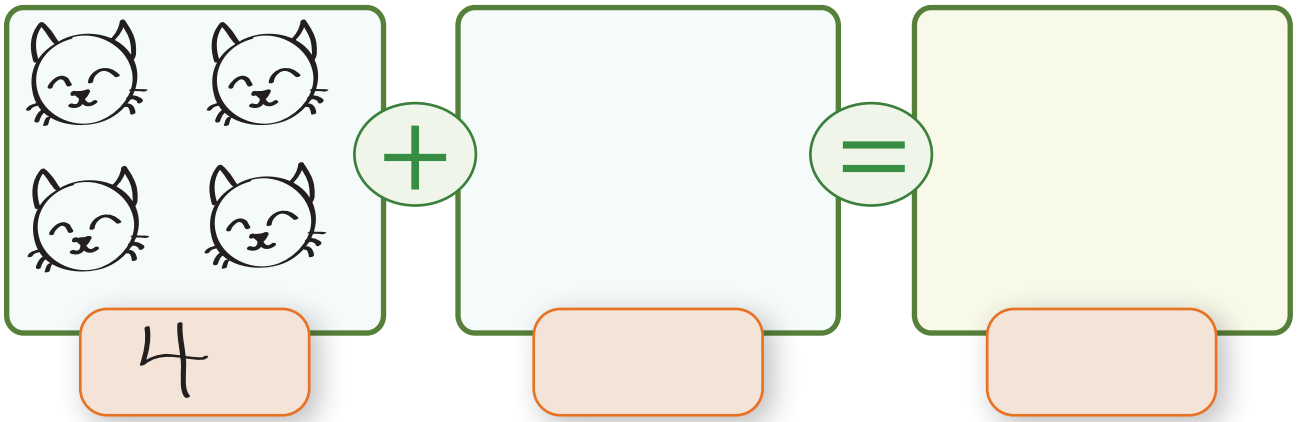

Loui has 4 cats and Jessy has 3 cats. How many cats are there in total?

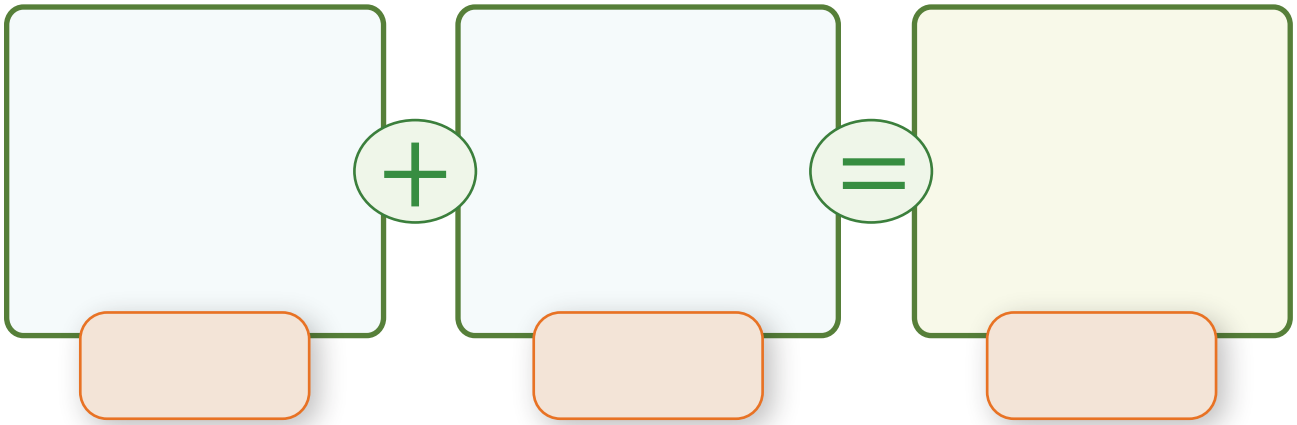

Peter has 2 birds and Matt has 5 birds. How many birds are there in total?

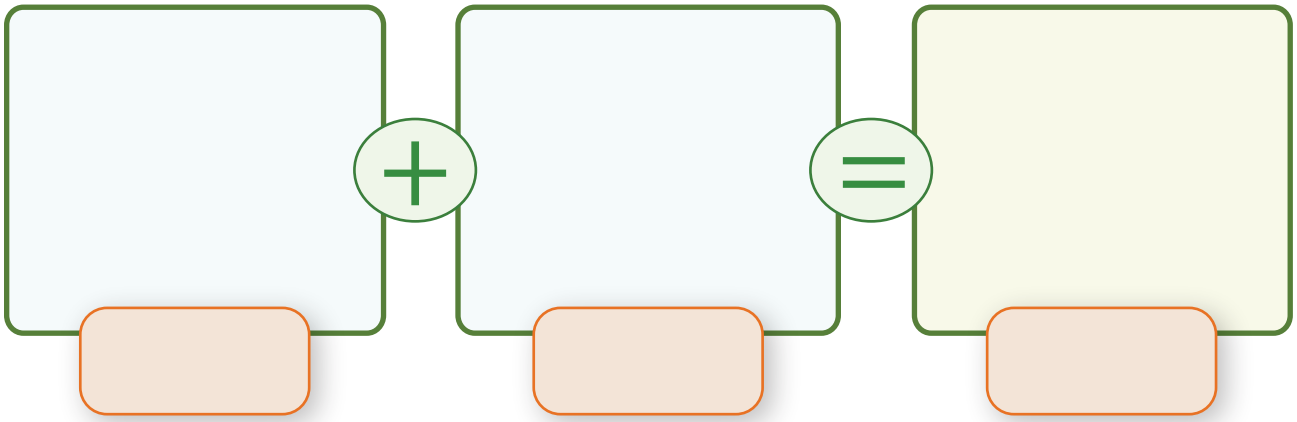

Annie has 6 bells and Tanya has 4 bells. How many bells are there in total?

© ThuVienTiengAnh.Com