Draw & Add

challenge

Read the questions below and draw the pictures. Then count your pictures to find the answer.

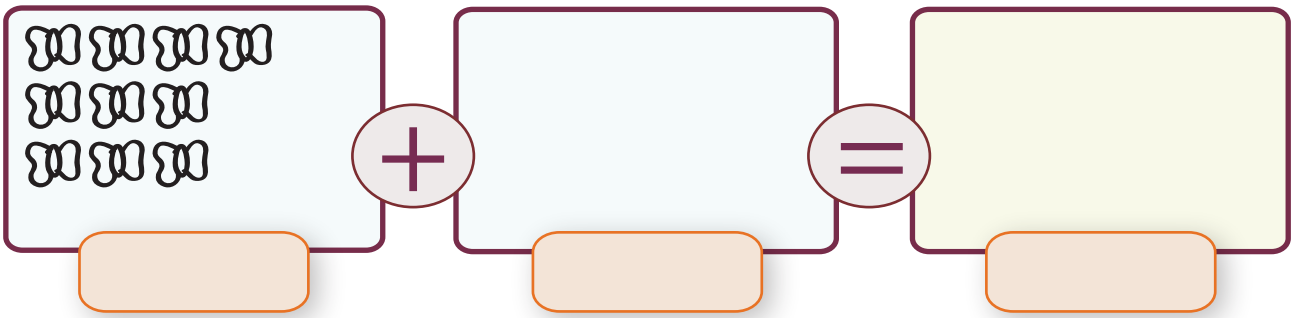

Kiara has 10 bows and Lia has 10 bows. How many bows are there in total?

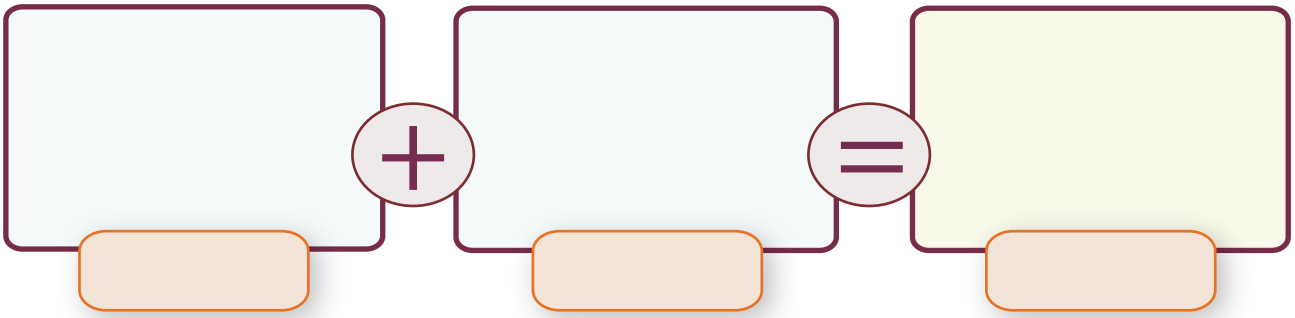

Nick has 9 flags and Rose has 6 flags. How many flags are there in total?

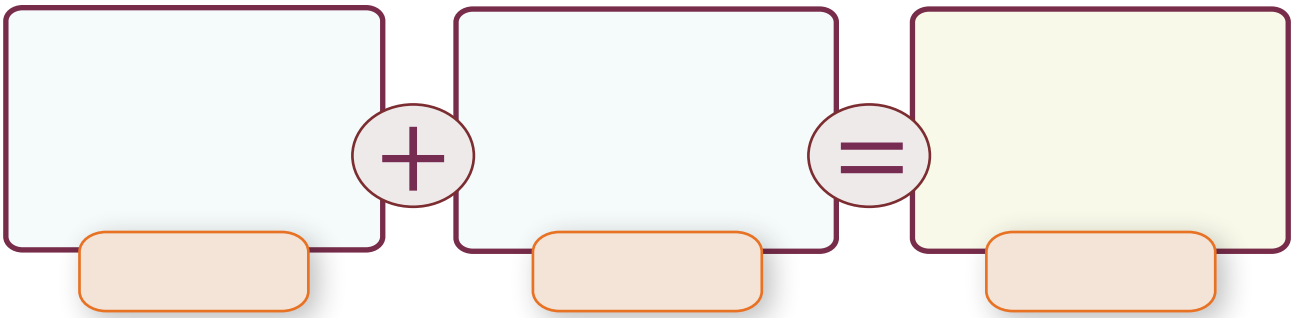

Dora has 7 marbles and Ben has 8 marbles. How many marbles are there in total?

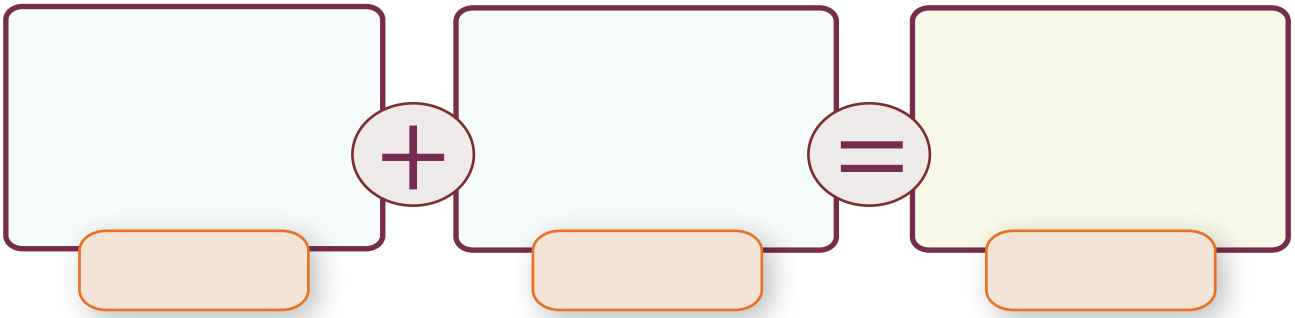

Ally has 12 cups and Jessy has 5 plates. How many dishes are there in total?

© ThuVienTiengAnh.Com