How Many Are Left?

Count how many pictures are in each box.
Trace each **X** to cross out the correct number of pictures. Count how many are left and write the number down.

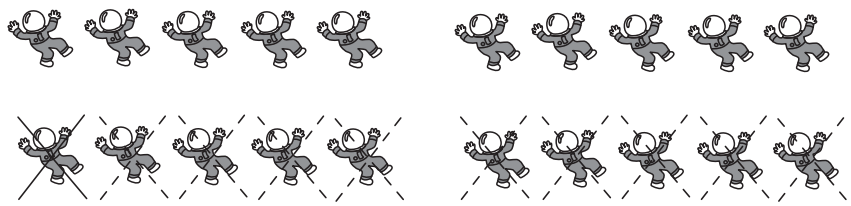	20 - 10 =
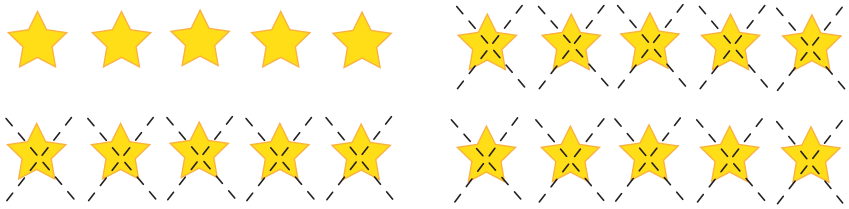	20 - 15 =
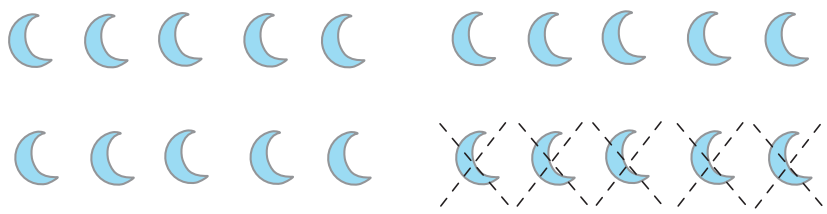	20 - 5 =
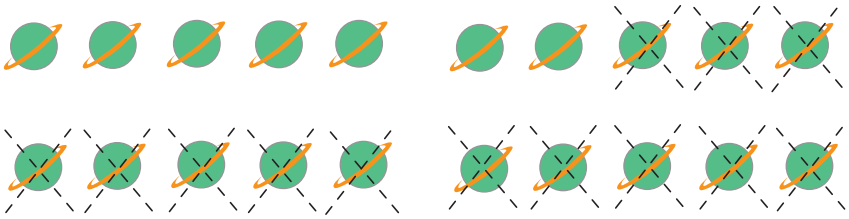	20 - 13 =
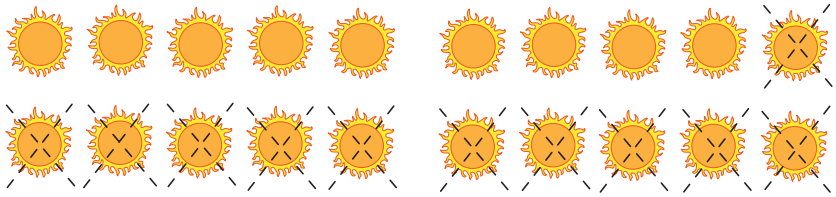	20 - 11 =

© ThuVienTiengAnh.Com