Division :

Equal Groups: Division 2

Directions: Make equal groups. Then write a division sentence for each picture and solve.

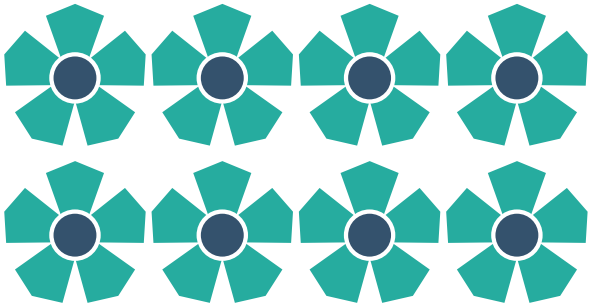

There are 8 flowers. Make groups of 4.

_____ ÷ _____ = _____

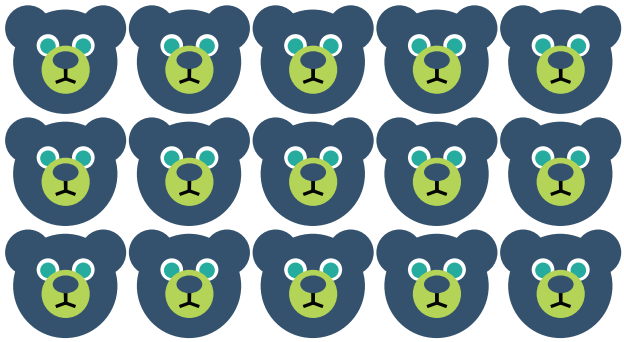

There are 15 bears. Make groups of 3.

_____ ÷ _____ = _____

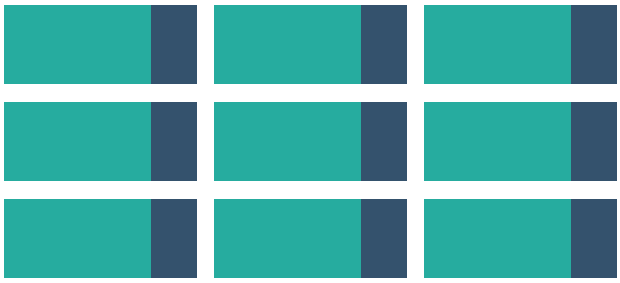

There are 9 bricks. Make groups of 3.

_____ ÷ _____ = _____

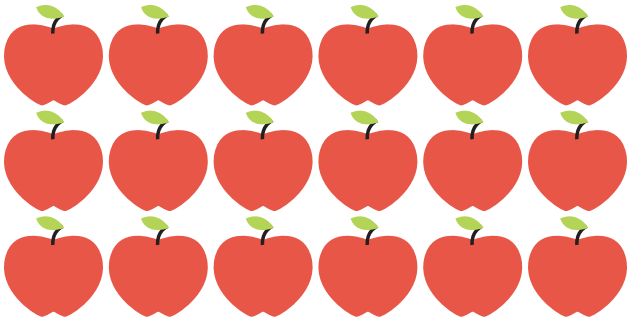

There are 18 apples. Make groups of 2.

_____ ÷ _____ = _____

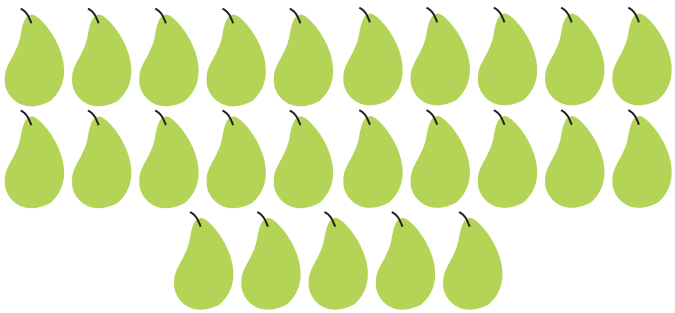

There are 25 pears. Make groups of 5.

_____ ÷ _____ = _____

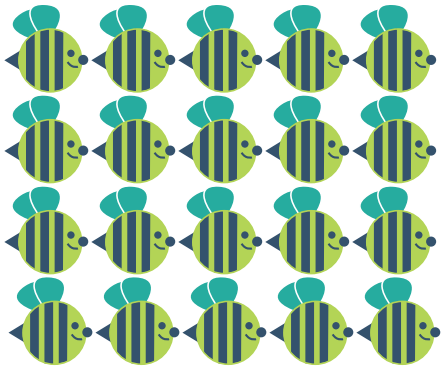

There are 20 bees. Make groups of 4.

_____ ÷ _____ = _____

© ThuVienTiengAnh.Com