Name _____ Date _____

Decompose 11–19: Tens and Ones #2

First, circle 10 ducks. **Then**, count how many more ducks there are. **Last**, write an equation to match the picture.

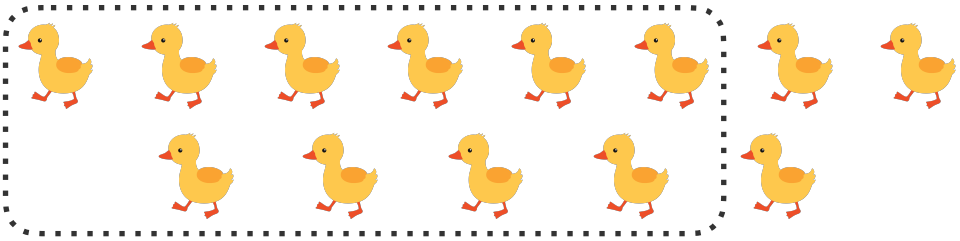

_____ + _____ = _____

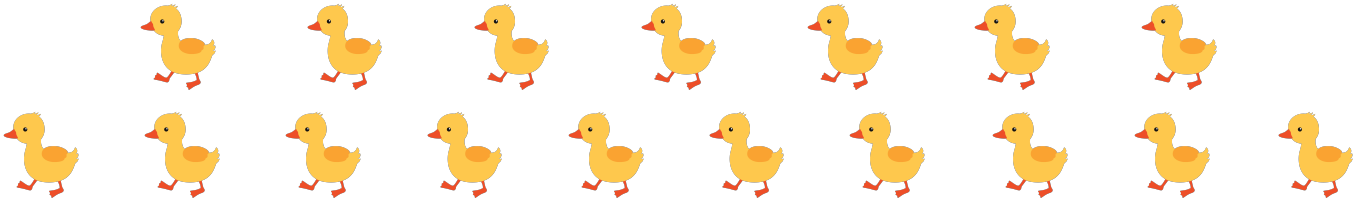

_____ + _____ = _____

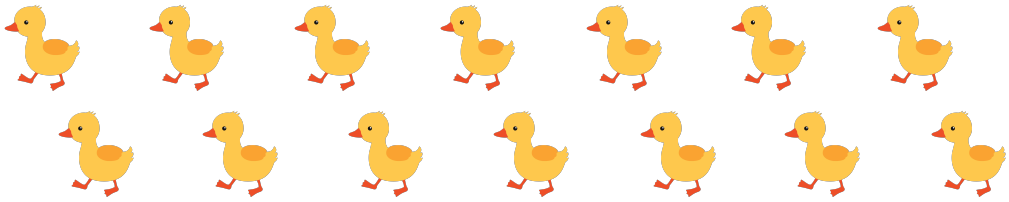

_____ + _____ = _____

© ThuVienTiengAnh.Com