




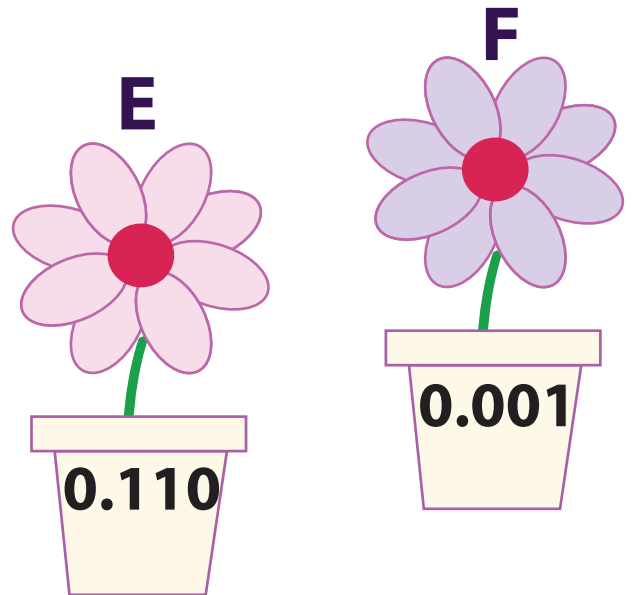




4th  
Grade

# Flower Puzzle: Practice Ordering Decimals

Order the decimal numbers on the flower pots from largest to smallest, then use the letters to answer the question below.



**What word describes these flowers?**

---