Dare To Compare

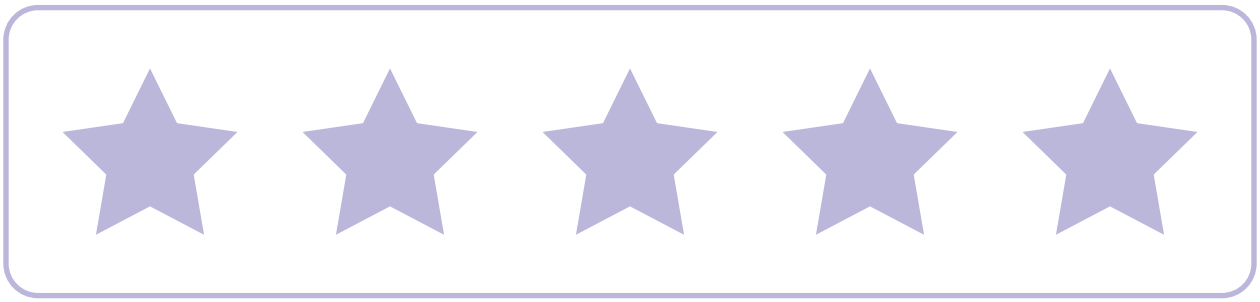

Count the stars in the box below.

Now decide if each group of shapes contains **less than**, **more than** or **equal to** the number of stars in the box. Circle your answer.

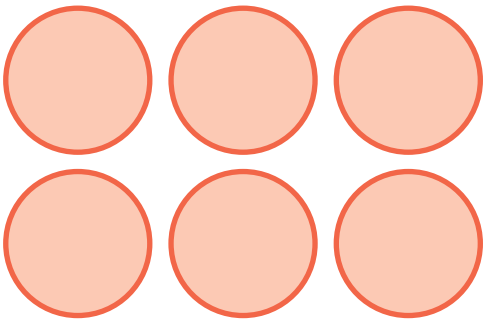

less than more than equal to

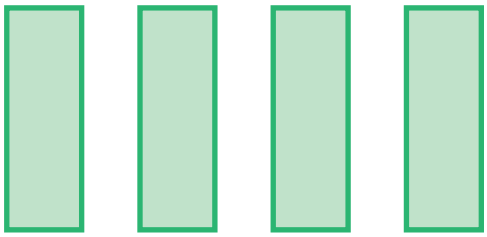

less than more than equal to

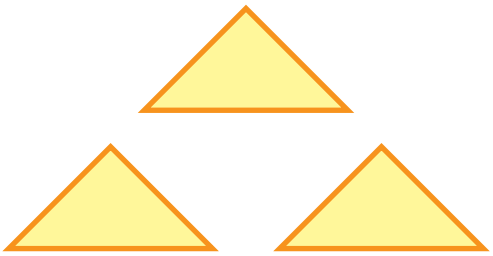

less than more than equal to

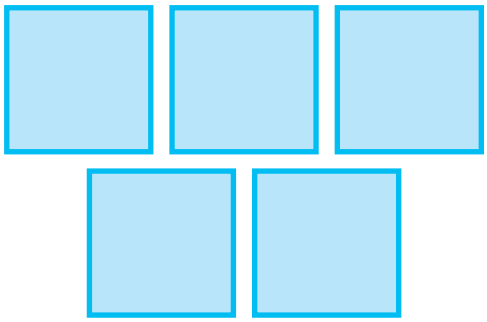

less than more than equal to

© ThuVienTiengAnh.Com