Counting by Making Groups

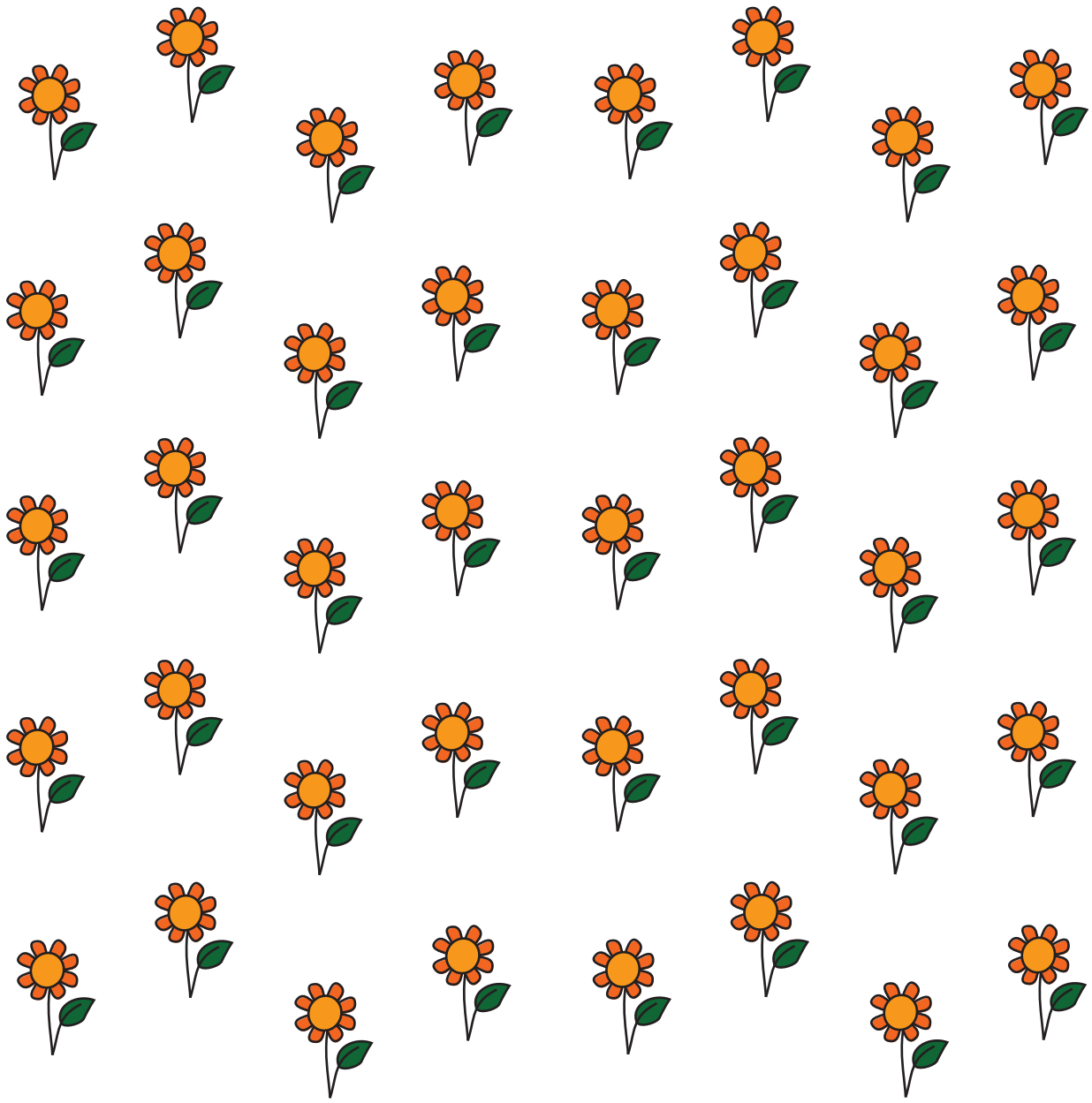

Circle the objects into groups of two.

How many groups of two are there? _____

How many objects are there total? _____

© ThuVienTiengAnh.Com

Counting by Making Groups

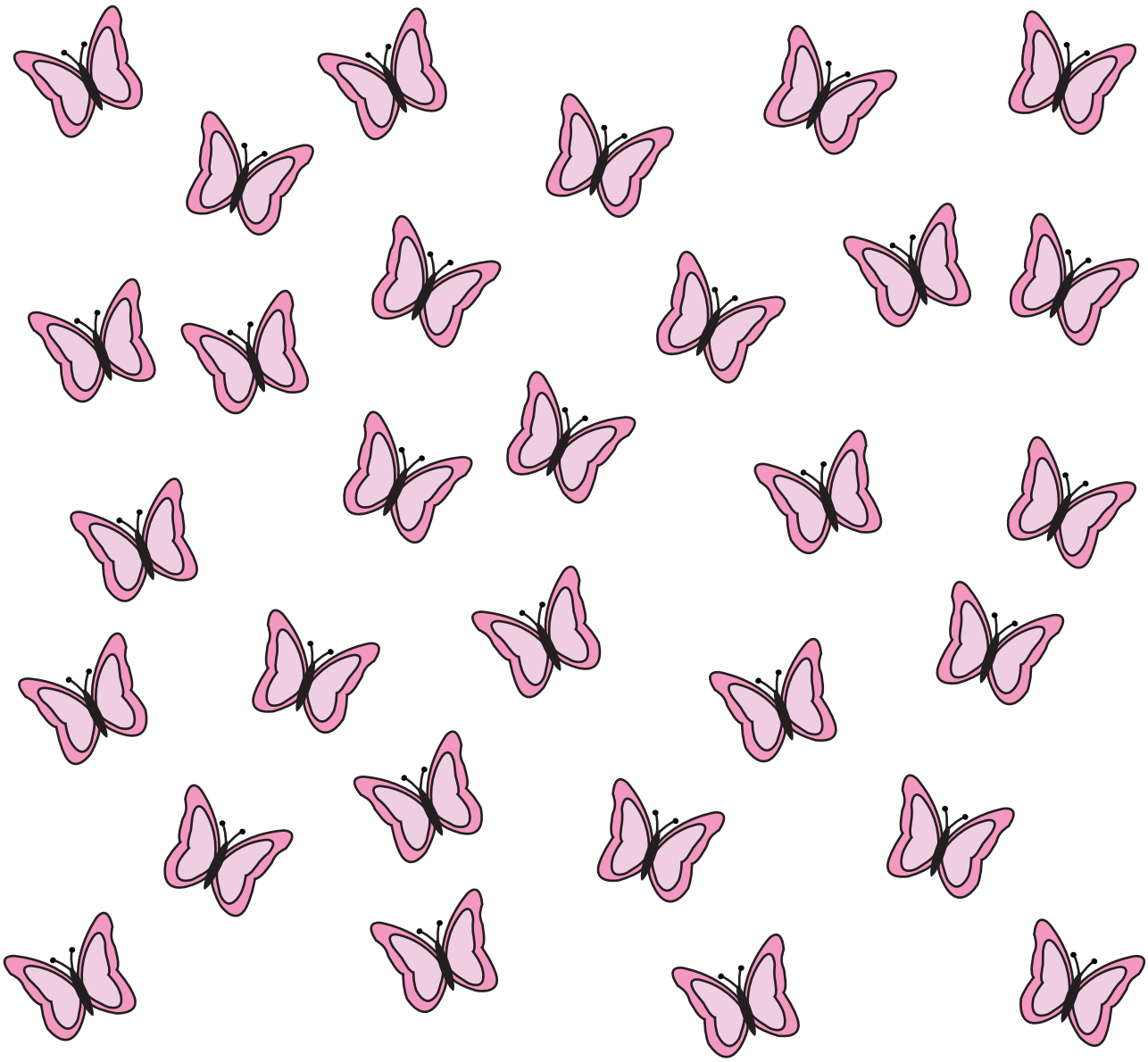

Circle the objects into groups of five.

How many groups of five are there? _____

How many objects are there total? _____

© ThuVienTiengAnh.Com

Counting by Making Groups

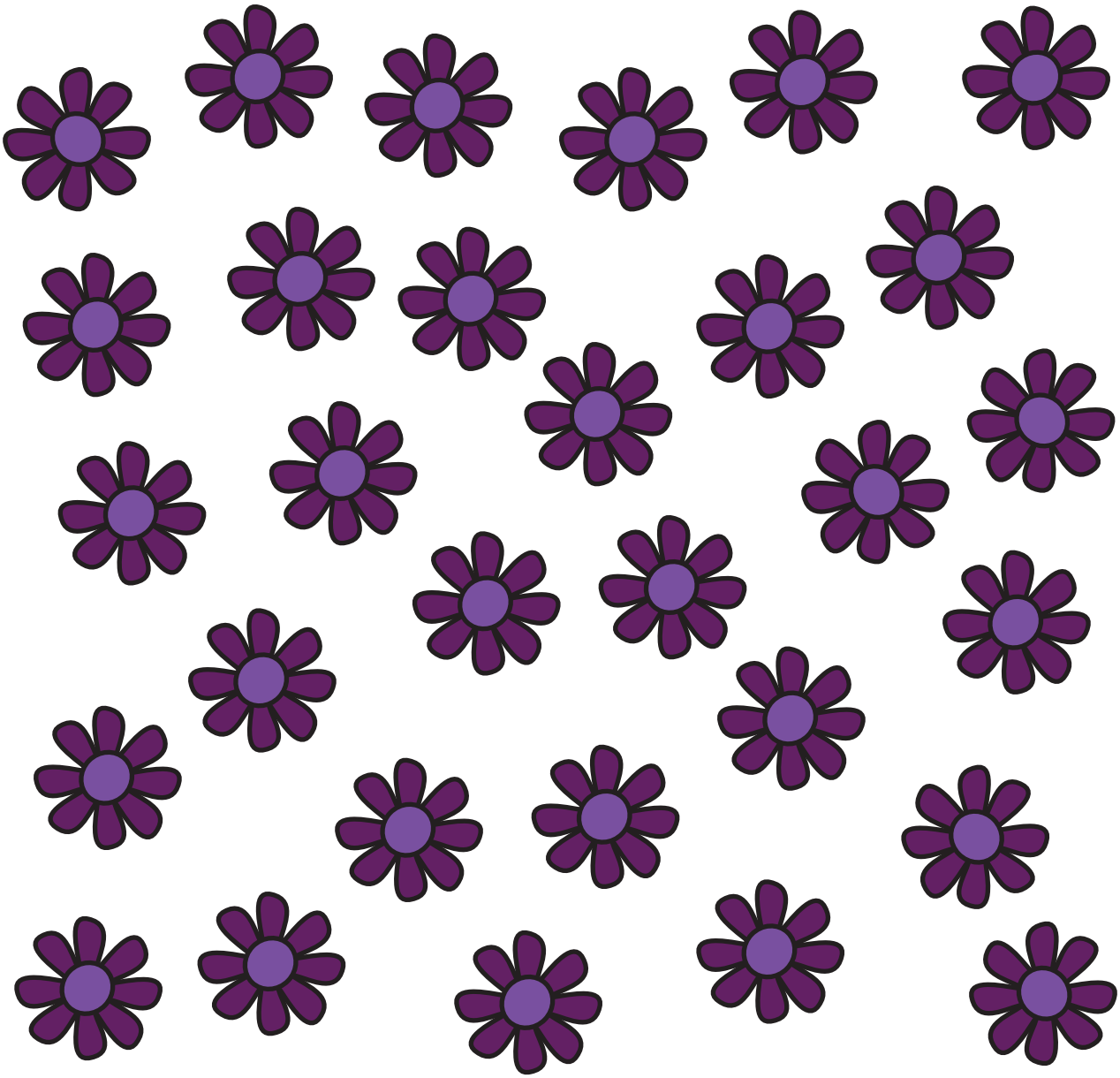

Circle the objects into groups of ten.

How many groups of ten are there? _____

How many objects are there total? _____

© ThuVienTiengAnh.Com